Name _____ Date _____

3rd Grade Readiness: Progress Assessment

Questions 1-3: Find the number shown by the base ten blocks.

1.

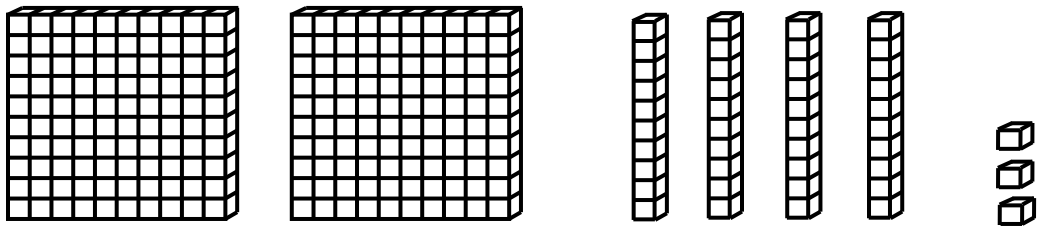

342 234 324 Answer: 243

2.

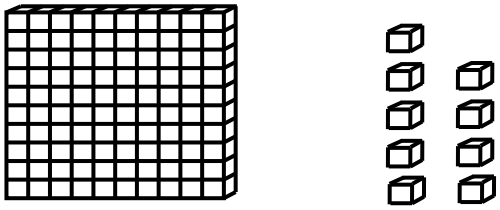

190 91 19 Answer: 109

3.

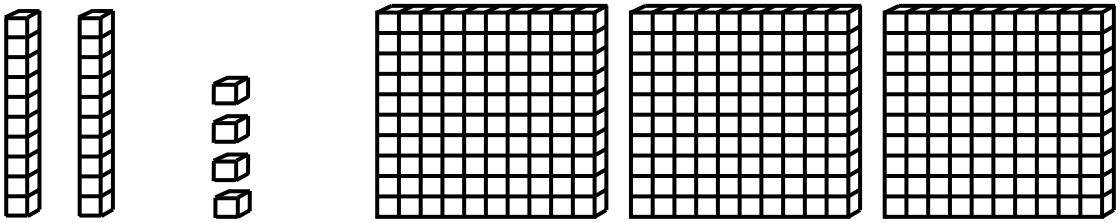

243 342 423 Answer: 324

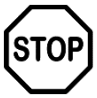

Please stop, put your pencil down and wait for the next directions.

© OAISD, June 2022

Number Correct = _____

3rd Grade Readiness: Progress Assessment

(continued)

Questions 4-6: Mentally add and subtract by 10 or 100.

4.

$$647 + 100$$

547 637 657 Answer: 747

5.

$$804 - 10$$

814 904 704 Answer: 794

6.

$$609 - 100$$

709 599 619 Answer: 509

STOP

Please stop, put your pencil down and wait for the next directions.

© OAISD, June 2022

Number Correct = _____

3rd Grade Readiness: Progress Assessment

(continued)

Questions 7-9: Compare the numbers. **(<, >, =)**

7.

351 ___ 348

< = Answer: >

8.

739 ___ 742

> = Answer: <

9.

801 ___ 796

< = Answer: >

STOP

Please stop, put your pencil down and wait for the next directions.

© OAISD, June 2022

Number Correct = _____

3rd Grade Readiness: Progress Assessment

(continued)

Questions 10-12: Add the numbers.

10.

$$\begin{array}{r} 46 \\ +\,32 \\ \hline \end{array}$$

Answer: 78

11.

$58 + 25 =$ _____

Answer: 83

12.

$$\begin{array}{r} 62 \\ +\,54 \\ \hline \end{array}$$

Answer: 116

STOP

Please stop, put your pencil down and wait for the next directions.

© OAISD, June 2022

Number Correct = _____

3rd Grade Readiness: Progress Assessment

(continued)

Questions 13-15: Subtract the numbers.

13.

$$\begin{array}{r} 57 \\ -\,25 \\ \hline \end{array}$$

Answer: 32

14.

$52 - 28 =$ _____

Answer: 24

15.

$$\begin{array}{r} 60 \\ -\,17 \\ \hline \end{array}$$

Answer: 43

STOP

Please stop, put your pencil down and wait for the next directions.

© OAISD, June 2022

Number Correct = _____

3rd Grade Readiness: Progress Assessment

(continued)

Question 16. When you are told to begin, answer as many as you can in 1 minute.

$9 + 3 =$ ***12***	$8 + 6 =$ ***14***
$8 + 8 =$ ***16***	$6 + 7 =$ ***13***
$8 + 7 =$ ***15***	$7 + 9 =$ ***16***
$7 + 5 =$ ***12***	$5 + 9 =$ ***14***
$9 + 8 =$ ***17***	$4 + 8 =$ ***12***
$9 + 6 =$ ***15***	$7 + 7 =$ ***14***
$9 + 9 =$ ***18***	$8 + 5 =$ ***13***

STOP

Please stop, put your pencil down and wait for the next directions.

© OAISD, June 2022

Number Correct = _____

3rd Grade Readiness: Progress Assessment

(continued)

Question 17. When you are told to begin, answer as many as you can in 1 minute.

$12 - 3 = 9$	$11 - 8 = 3$
$13 - 9 = 4$	$14 - 5 = 9$
$16 - 8 = 8$	$12 - 9 = 3$
$11 - 7 = 4$	$15 - 8 = 7$
$12 - 6 = 6$	$11 - 2 = 9$
$16 - 9 = 7$	$13 - 5 = 8$
$15 - 6 = 9$	$14 - 7 = 7$

STOP

Please stop, put your pencil down and wait for the next directions.

© OAISD, June 2022

Number Correct = _____