1st Grade Fall Guided Review

Readiness Standard 2 - K.CC.7

Name_____ Date_____

Learning Target: I will compare numbers to 10.

1.

Which number is **greater**?

○ 2 ○ 7

2.

Which number is **greater**?

○ 9 ○ 4

3.

Which number is **less**?

○ 5 ○ 7

© OAISD, November 2018

Quick Check - Form A

1st Grade - Readiness Standard 2 - K.CC.7

Name_____ Date_____

Learning Target: I will compare numbers to 10.

Directions: Choose the number that is **greater**? (Work time: 1 minute)

1.	○ 2	○ 5
2.	○ 7	○ 4
3.	○ 8	○ 3

Directions: Choose the number that is **less**? (Work time: 1 minute)

4.	○ 4	○ 9
5.	○ 8	○ 7
6.	○ 3	○ 2

© OAISD, November 2018

Growth Chart

1st Grade - Readiness Standard 2 - K.CC.7

Name_____ Date_____

Learning Target: I will compare numbers to 10.

Goal: 5 out of 6 correct

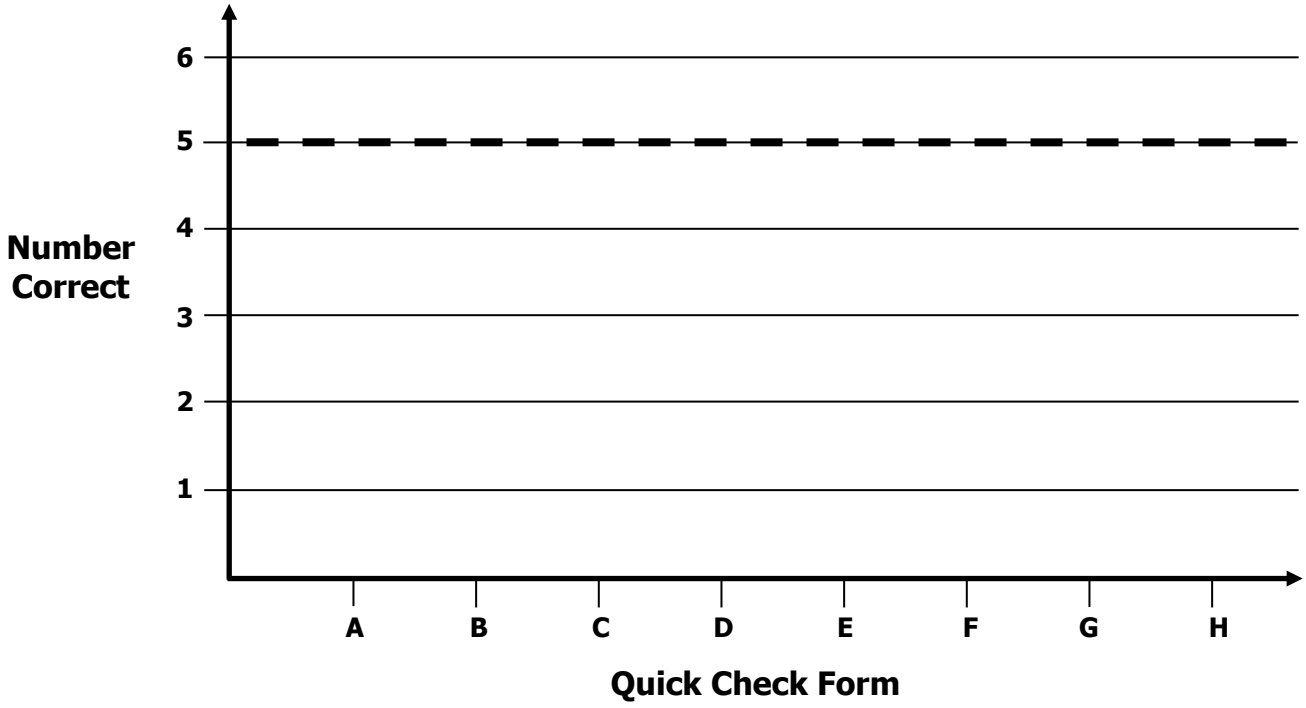

Intervention	Date	Score
Session 1:		
Session 2:		
Session 3:		
Session 4:		
Session 5:		
Session 6:		
Session 7:		
Session 8:		

© OAISD, November 2018

Session 2: Guided Practice (We do)

1st Grade - Readiness Standard 2 - K.CC.7

Learning Target: I will compare numbers to 10.

Materials:

- 1 set of number-cards (1- 10) per student
- 1 ten-frame mat per student
- 20 counters per student

We Do Together: (Teacher Actions)

- Build each number with counters on a 10-frame.
- Explain how you know you are correct.

1. Circle the **greater** number. **5** **2**	**2.** Circle the **lesser** number. **7** **3**

You Do Together: (As a class, or in small groups)

- Students take turns leading to compare numbers up to 10.

3. Circle the **greater** number. **4** **6**	**4.** Circle the **lesser** number. **8** **7**
5. Circle the **lesser** number. **10** **8**	**6.** Circle the **greater** number. **5** **7**

© OAISD, November 2018

Quick Check - Form B

1st Grade - Readiness Standard 2 - K.CC.7

Name_____ Date_____

Learning Target: I will compare numbers to 10.

Directions: Choose the number that is **greater**? (Work time: 1 minute)

1.	○ 6	○ 4
2.	○ 2	○ 7
3.	○ 5	○ 3

Directions: Choose the number that is **less**? (Work time: 1 minute)

4.	○ 9	○ 6
5.	○ 5	○ 2
6.	○ 3	○ 8

© OAISD, November 2018

Name _____ Date _____

Learning Target: I will compare numbers to 10. 1st Grade - Readiness Standard 2 - K.CC.7

Session 3: Guided Practice (We Do)

We Do Together: (Teacher Actions)

- Draw each number on a 10-frame.
- Explain how you know you are correct.

1.

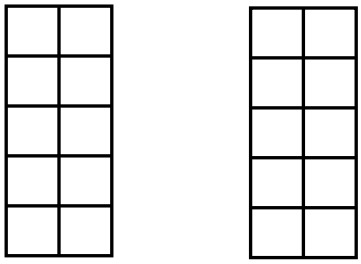

Circle the **greater** number.

7 **6**

2.

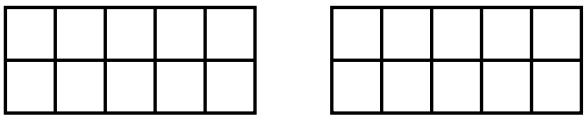

Circle the **lesser** number.

5 **9**

You Do Together: (As a class, or in small groups)

- Students take turns leading to compare two more sets of numbers.

3.

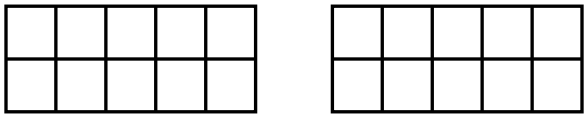

Circle the **lesser** number.

8 **10**

4.

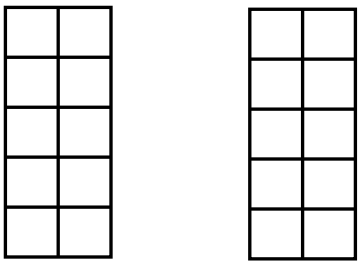

Circle the **greater** number.

9 **7**

© OAISD, November 2018

Quick Check - Form C

1st Grade - Readiness Standard 2 - K.CC.7

Name_____ Date_____

Learning Target: I will compare numbers to 10.

Directions: Choose the number that is **greater**? (Work time: 1 minute)

1.	○ 9	○ 6
2.	○ 5	○ 2
3.	○ 3	○ 8

Directions: Choose the number that is **less**? (Work time: 1 minute)

4.	○ 1	○ 4
5.	○ 2	○ 7
6.	○ 5	○ 3

© OAISD, November 2018

Name _____ Date _____

Learning Target: I will compare numbers to 10 **Readiness for:** Comparing numbers to 99

Session 4: Guided Practice (We Do)

We Do Together: (Teacher Actions)

- Visualize each number in your head before circling your answer.
- Show or explain how you know you are correct.

1. Circle the **greater** number. **2** **5**	**2.** Circle the **lesser** number. **7** **4**

You Do Together: (As a class, or in small groups)

- Students take turns leading to compare numbers up to 10.

3. Circle the **greater** number. **6** **4**	**4.** Circle the **lesser** number. **8** **7**
5. Circle the **lesser** number. **8** **10**	**6.** Circle the **greater** number. **9** **6**

© OAISD, November 2018

Quick Check - Form D

1st Grade - Readiness Standard 2 - K.CC.7

Name_____ Date_____

Learning Target: I will compare numbers to 10.

Directions: Choose the number that is **greater**? (Work time: 1 minute)

1.	○ 4	○ 9
2.	○ 8	○ 7
3.	○ 2	○ 5

Directions: Choose the number that is **less**? (Work time: 1 minute)

4.	○ 3	○ 5
5.	○ 7	○ 4
6.	○ 9	○ 6

© OAISD, November 2018

Name _____ Date _____

Learning Target: I will compare numbers to 10. 1st Grade - Readiness Standard 2 - K.CC.7

Session 5: Guided Practice (We Do)

We Do Together: (Teacher Actions)

- Draw each number on a 10-frame.
- Explain how you know you are correct.

1. Circle the **greater** number. 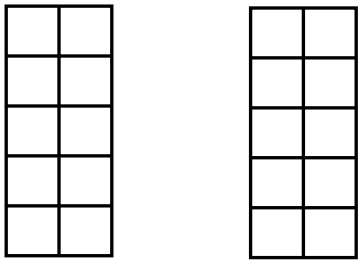 **7** **8**	**2.** Circle the **lesser** number. 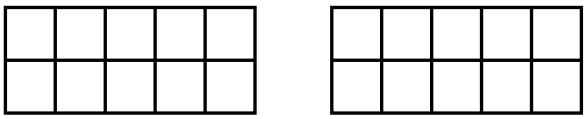 **5** **7**

You Do Together: (As a class, or in small groups)

- Students take turns leading to compare two more sets of numbers.

3. Circle the **lesser** number. 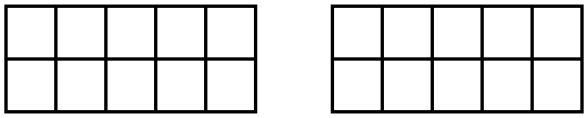 **10** **9**	**4.** Circle the **greater** number. 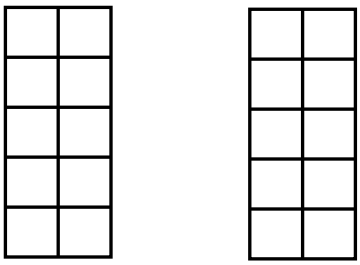 **6** **7**

© OAISD, November 2018

Quick Check - Form E

1st Grade - Readiness Standard 2 - K.CC.7

Name_____ Date_____

Learning Target: I will compare numbers to 10.

Directions: Choose the number that is **greater**? (Work time: 1 minute)

1.	○ 2	○ 5
2.	○ 7	○ 4
3.	○ 8	○ 3

Directions: Choose the number that is **less**? (Work time: 1 minute)

4.	○ 4	○ 9
5.	○ 8	○ 7
6.	○ 3	○ 2

© OAISD, November 2018

Name _____ Date _____

Learning Target: I will compare numbers to 10. 1st Grade - Readiness Standard 2 - K.CC.7

Session 6: Guided Practice (We Do)

We Do Together: (Teacher Actions)

- Draw each number on a 10-frame.
- Explain how you know you are correct.

1. Circle the **greater** number. 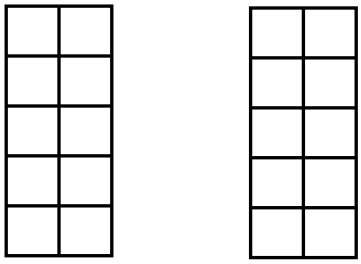 **7** **6**	**2.** Circle the **lesser** number. 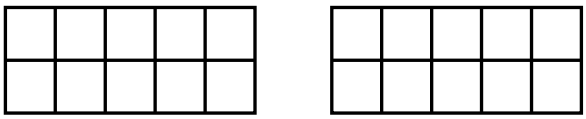 **5** **9**

You Do Together: (As a class, or in small groups)

- Students take turns leading to compare two more sets of numbers.

3. Circle the **lesser** number. 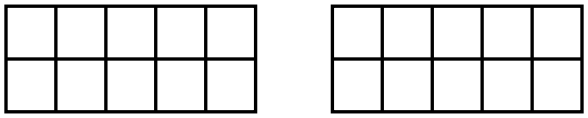 **8** **10**	**4.** Circle the **greater** number. 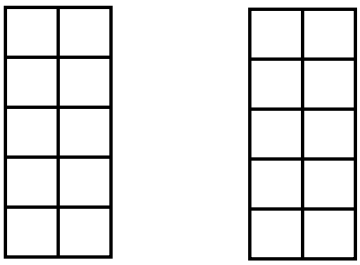 **9** **7**

© OAISD, November 2018

Quick Check - Form F

1st Grade - Readiness Standard 2 - K.CC.7

Name_____ Date_____

Learning Target: I will compare numbers to 10.

Directions: Choose the number that is **greater**? (Work time: 1 minute)

1.	○ 6	○ 4
2.	○ 2	○ 7
3.	○ 5	○ 3

Directions: Choose the number that is **less**? (Work time: 1 minute)

4.	○ 9	○ 6
5.	○ 5	○ 2
6.	○ 3	○ 8

© OAISD, November 2018

Name _____ Date _____

Learning Target: I will compare numbers to 10 **Readiness for:** Comparing numbers to 99

Session 7: Guided Practice (We Do)

We Do Together: (Teacher Actions)

- Visualize each number in your head before circling your answer.
- Show or explain how you know you are correct.

1. Circle the **greater** number. **2** **7**	**2.** Circle the **lesser** number. **7** **9**

You Do Together: (As a class, or in small groups)

- Students take turns leading to compare numbers up to 10.

3. Circle the **greater** number. **6** **5**	**4.** Circle the **lesser** number. **8** **6**
5. Circle the **lesser** number. **7** **10**	**6.** Circle the **greater** number. **9** **8**

© OAISD, November 2018

Quick Check - Form G

1st Grade - Readiness Standard 2 - K.CC.7

Name_____ Date_____

Learning Target: I will compare numbers to 10.

Directions: Choose the number that is **greater**? (Work time: 1 minute)

1.	○ 9	○ 6
2.	○ 5	○ 2
3.	○ 3	○ 8

Directions: Choose the number that is **less**? (Work time: 1 minute)

4.	○ 1	○ 4
5.	○ 2	○ 7
6.	○ 5	○ 3

© OAISD, November 2018

Name _____ Date _____

Learning Target: I will compare numbers to 10 **Readiness for:** Comparing numbers to 99

Session 8: Guided Practice (We Do)

We Do Together: (Teacher Actions)

- Visualize each number in your head before circling your answer.
- Show or explain how you know you are correct.

1. Circle the **greater** number. **2** **5**	**2.** Circle the **lesser** number. **7** **4**

You Do Together: (As a class, or in small groups)

- Students take turns leading to compare numbers up to 10.

3. Circle the **greater** number. **6** **4**	**4.** Circle the **lesser** number. **8** **7**
5. Circle the **lesser** number. **8** **10**	**6.** Circle the **greater** number. **9** **6**

© OAISD, November 2018

Quick Check - Form H

1st Grade - Readiness Standard 2 - K.CC.7

Name_____ Date_____

Learning Target: I will compare numbers to 10.

Directions: Choose the number that is **greater**? (Work time: 1 minute)

1.	○ 4	○ 9
2.	○ 8	○ 7
3.	○ 2	○ 5

Directions: Choose the number that is **less**? (Work time: 1 minute)

4.	○ 3	○ 5
5.	○ 7	○ 4
6.	○ 9	○ 6

© OAISD, November 2018