3rd Grade Fall Guided Review

Readiness Standard 1 - 2.NBT.3

Name_____ Date_____

Learning Target: I will identify numbers to 1,000.

1.

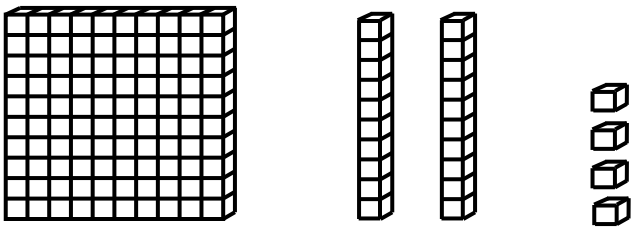

Which number is shown by the base ten blocks?

○ 421 ○ 124 ○ 142 ○ 214

2.

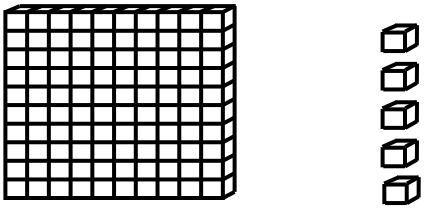

Which number is shown by the base ten blocks?

○ 15 ○ 51 ○ 105 ○ 150

3.

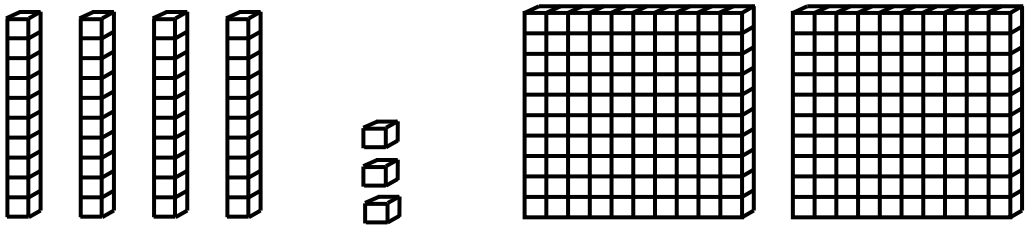

Which number is shown by the base ten blocks?

○ 432 ○ 234 ○ 243 ○ 423

© OAISD, November 2018

Quick Check - Form A

3rd Grade - Readiness Standard 1 - 2.NBT.3

Name_____ Date_____

Learning Target: I will identify numbers to 1,000.

Directions: Write each number shown by the base ten blocks. (Work time: 3 minutes)

1.

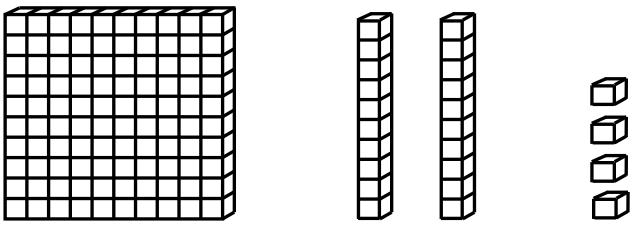

_____

2.

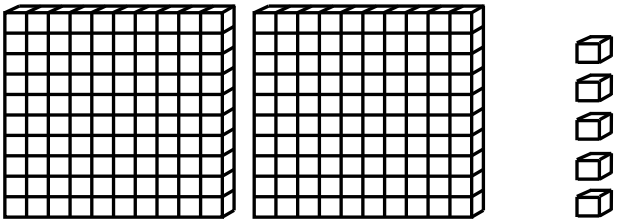

_____

3.

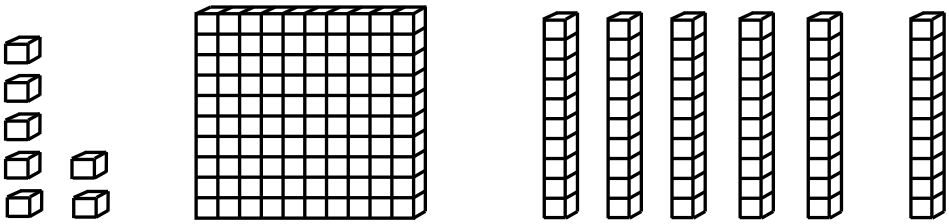

_____

© OAISD, November 2018

Quick Check - Form A

3rd Grade - Readiness Standard 1 - 2.NBT.3

4.

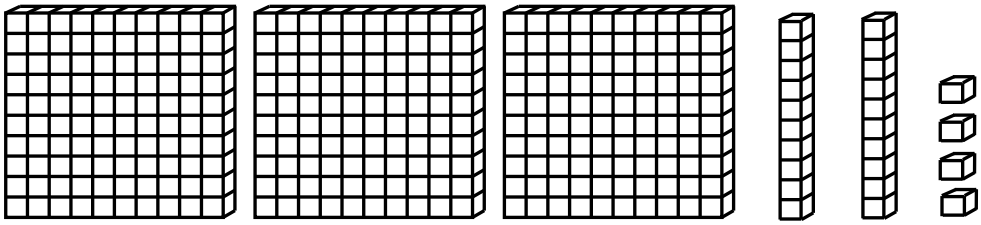

_____

5.

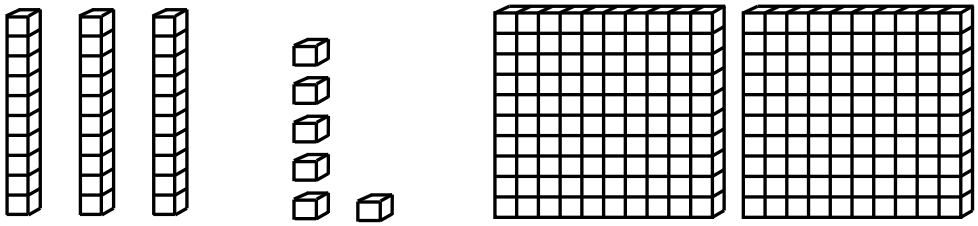

_____

6.

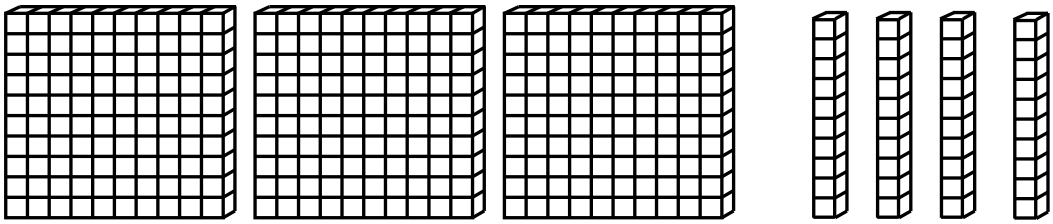

_____

© OAISD, November 2018

Growth Chart

3rd Grade - Readiness Standard 1 - 2.NBT.3

Name_____ Date_____

Learning Target: I will identify numbers to 1,000.

Goal: 5 out of 6 correct

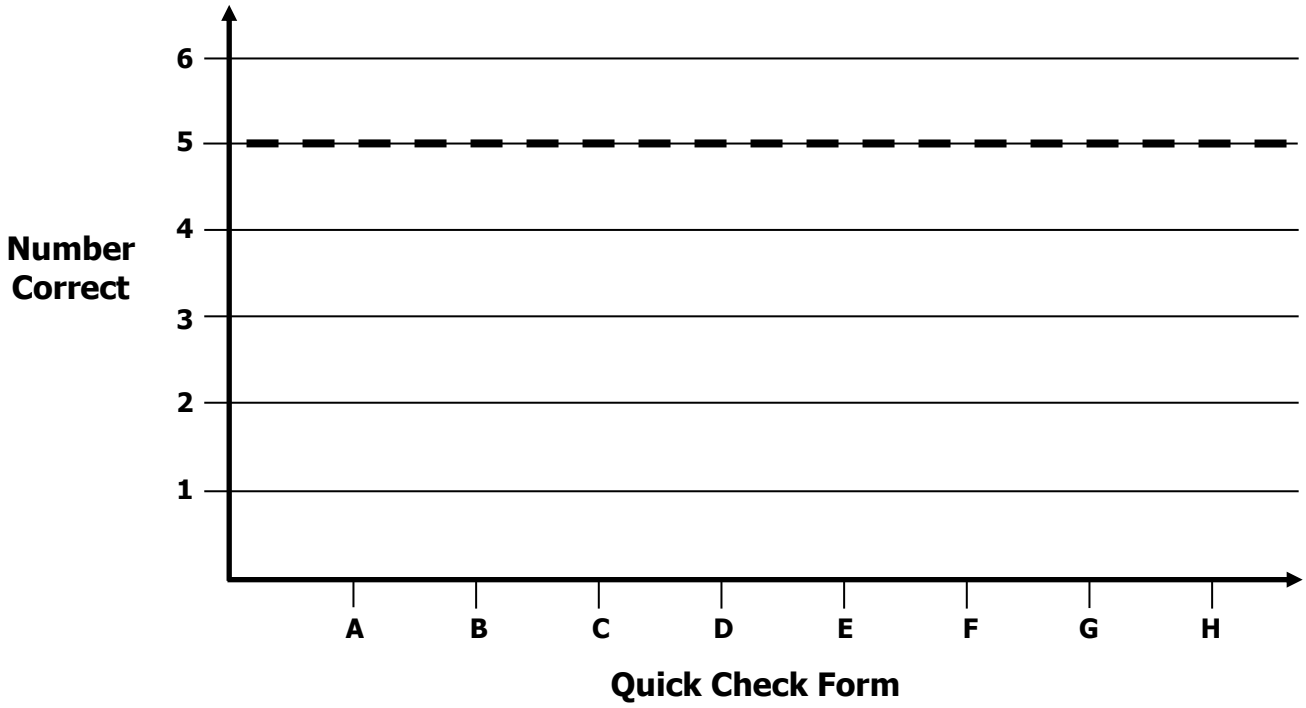

Intervention	Date	Score
Session 1:		
Session 2:		
Session 3:		
Session 4:		
Session 5:		
Session 6:		
Session 7:		
Session 8:		

© OAISD, November 2018

Session 2: Guided Practice (We Do)

3rd Grade - Readiness Standard 1 - 2.NBT.3

Learning Target: I will identify numbers to 1,000

Materials:

- 1 Guided Practice handout per student.
- 1 set of Place-Value cards per student.
- 1 set of Place-Value blocks per student. (10 hundreds, 10 tens, and 10 ones)

We Do Together: (Teacher Actions)

- Use base-ten blocks to build the mystery number.
- Then, build and say the expanded and standard form the mystery number.

Supporting Math Talk:

- *The mystery number has ___ hundreds, ___ tens and ___ ones.*
- *The expanded form of the number is _00 + _0 + _.*
- *And, the standard form of the number is _ _ _ .*

1. What number can be shown using 2 ones, 6 hundreds and 5 tens?
2. What number can be shown using 4 tens, 9 ones, and 7 hundreds?
3. What number can be shown using 4 hundreds, 3 ones, and 5 tens?
4. What number can be shown using 7 ones, 2 tens, and 5 hundreds?

© OAISD, November 2018

Session 2: Guided Practice (We Do – Cont.)

3rd Grade - Readiness Standard 1 - 2.NBT.3

You Do Together: (As a class, or in small groups)

- Students take turns leading to find the mystery number using base-ten blocks and place-value cards.

Supporting Math Talk:

- *The mystery number has ___ hundreds, ___ tens and ___ ones.*
- *The expanded form of the number is _00 + _0 + _*
- *And, the standard form of the number is _ _ _*

5. What number can be shown using 7 ones, 4 hundreds and 5 tens?
6. What number can be shown using 4 tens, 3 ones, and 6 hundreds?
7. What number can be shown using 3 hundreds, 8 ones, and 2 tens?
8. What number can be shown using 6 ones, 4 tens, and 5 hundreds?
9. What number can be shown using 4 hundreds, 9 tens, and 3 ones?
10. What number can be shown using 6 ones, 7 hundreds and 3 tens?

© OAISD, November 2018

Quick Check - Form B

3rd Grade - Readiness Standard 1 - 2.NBT.3

Name_____ Date_____

Learning Target: I will identify numbers to 1,000.

Directions: Write each number shown by the base ten blocks. (Work time: 3 minutes)

1.

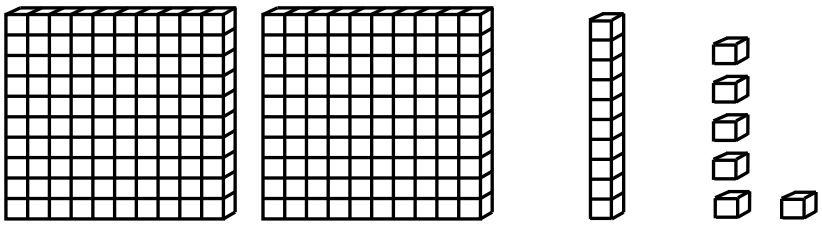

_____

2.

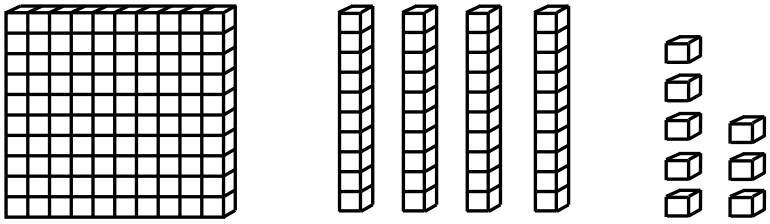

_____

3.

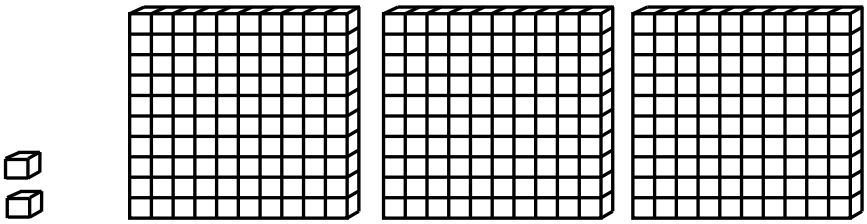

_____

© OAISD, November 2018

Quick Check - Form B

3rd Grade - Readiness Standard 1 - 2.NBT.3

4.

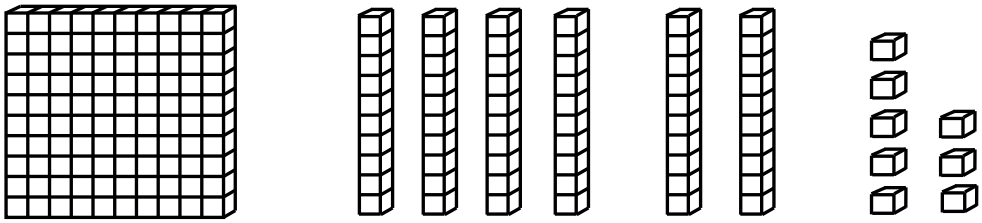

_____

5.

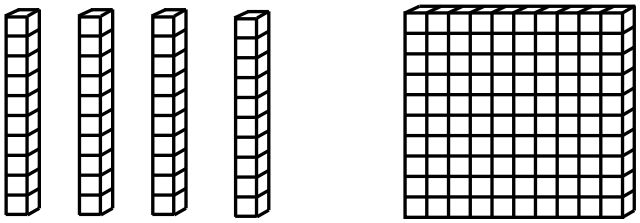

_____

6.

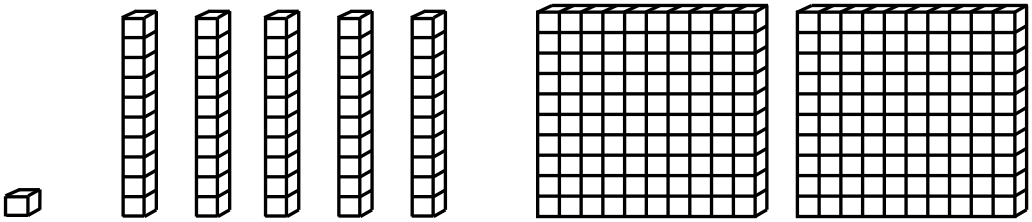

_____

© OAISD, November 2018

Name _____ Date _____

Learning Target: I will identify numbers to 1,000 3rd Grade - Readiness Standard 1 - 2.NBT.3

Session 3: Guided Practice (We Do)

We Do Together: (Teacher Actions)

- Use math drawings to build the mystery number.
- Then, write and say the expanded and standard form the mystery number

Supporting Math Talk:

- *The mystery number has ___ hundreds, ___ tens and ___ ones.*
- *The expanded form is ___ and the standard form of the number is ___.*

1.	What number can be shown using 3 hundreds, 6 ones and 4 tens? _____
2.	What number can be shown using 8 tens, 2 hundreds and 5 ones? _____
3.	What number can be shown using 7 ones, 4 tens and 5 hundreds? _____

© OAISD, November 2018

Name _____ Date _____

Learning Target: I will identify numbers to 1,000 3rd Grade - Readiness Standard 1 - 2.NBT.3

Session 3: Guided Practice (We Do - Continued)

You Do Together: (As a class, or in small groups)

- Students take turns leading to find the mystery number using math drawings and the expanded form.

4.	What number can be shown using 6 tens, 3 hundreds and 4 ones? _____
5.	What number can be shown using 5 ones, 4 tens and 2 hundreds? _____
6.	What number can be shown using 5 hundreds, 7 ones and 4 tens? _____

© OAISD, November 2018

Quick Check - Form C

3rd Grade - Readiness Standard 1 - 2.NBT.3

Name_____ Date_____

Learning Target: I will identify numbers to 1,000.

Directions: Write each number shown by the base ten blocks. (Work time: 3 minutes)

1.

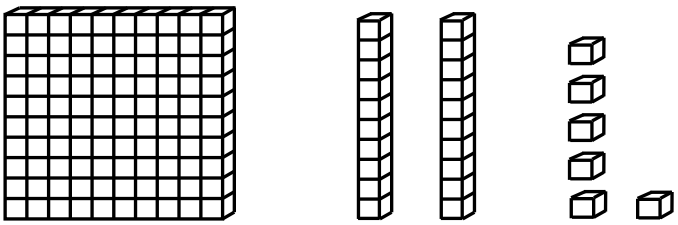

_____

2.

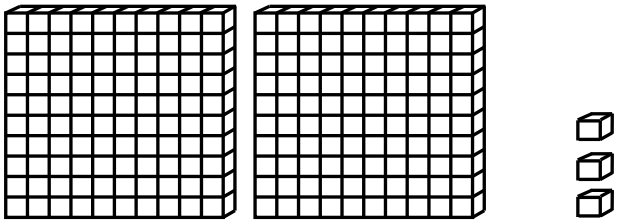

_____

3.

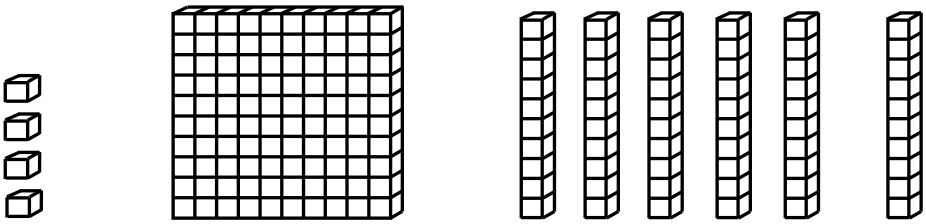

_____

© OAISD, November 2018

Quick Check - Form C

3rd Grade - Readiness Standard 1 - 2.NBT.3

4.

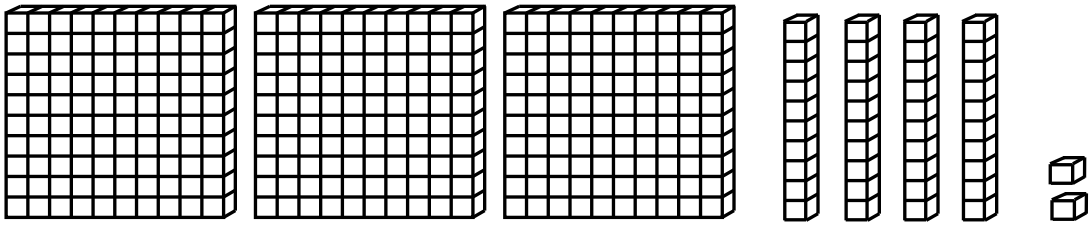

_____

5.

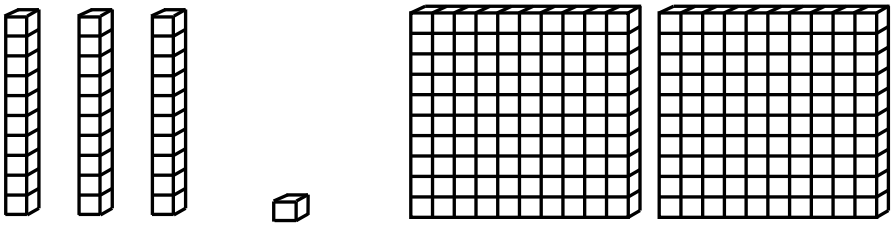

_____

6.

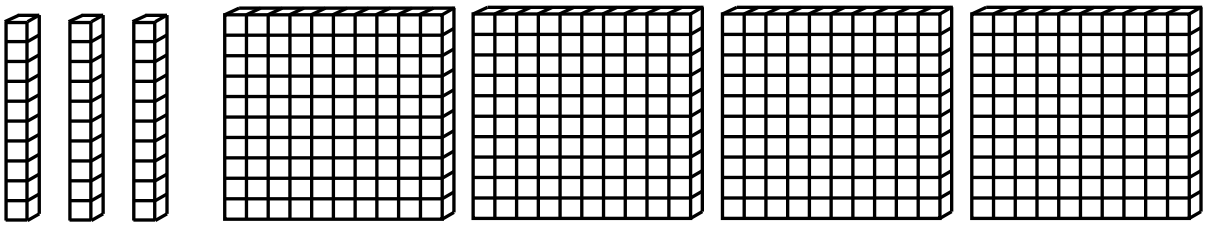

_____

© OAISD, November 2018

Name _____ Date _____

Learning Target: I will identify numbers to 1,000 3rd Grade - Readiness Standard 1 - 2.NBT.3

Session 4: Guided Practice (We Do)

We Do Together: (Teacher Actions)

- For each number shown below, write and say the standard form or the number if you know it.
- Use the expanded form of the number to check your answer or to find your answer.

Supporting Math Talk:

- *The number has ___ hundreds, ___ tens and ___ ones.*
- *The expanded form of the number is ___ and the standard form is ___.*

1.

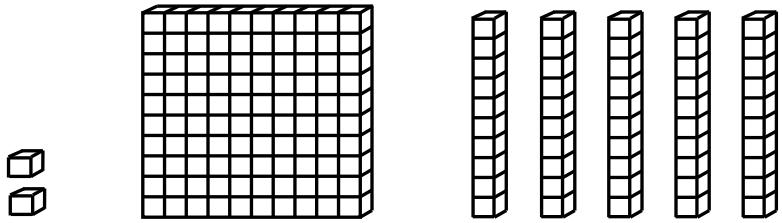

_____

2.

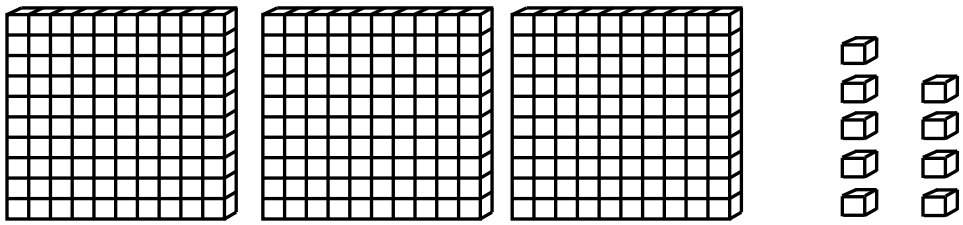

_____

3.

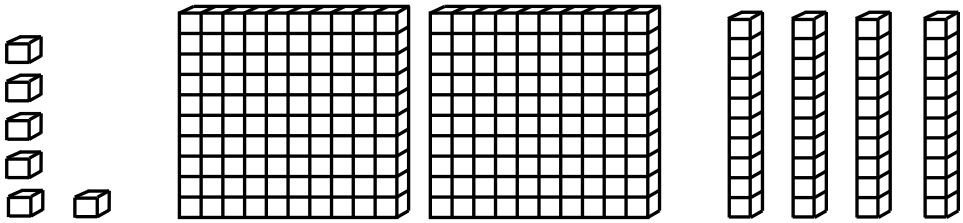

_____

© OAISD, November 2018

Name _____ Date _____

Learning Target: I will identify numbers to 1,000 3rd Grade - Readiness Standard 1 - 2.NBT.3

Session 4: Guided Practice (We Do - Continued)

You Do Together: (As a class, or in small groups)

- Students take turns leading to find the standard form of each number shown below.

Supporting Math Talk:

- *The number has ___ hundreds, ___ tens and ___ ones.*
- *The expanded form of the number is ___ and the standard form is ___.*

4.

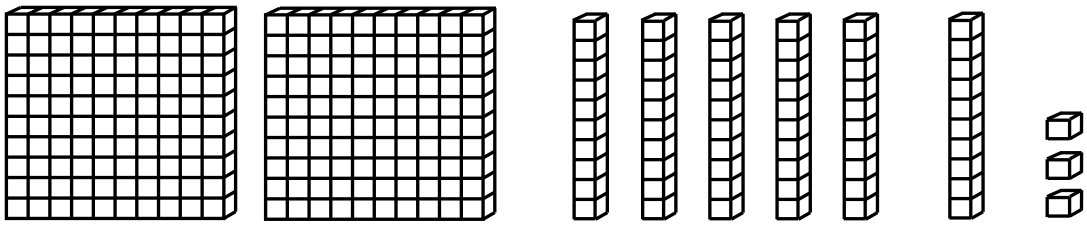

_____

5.

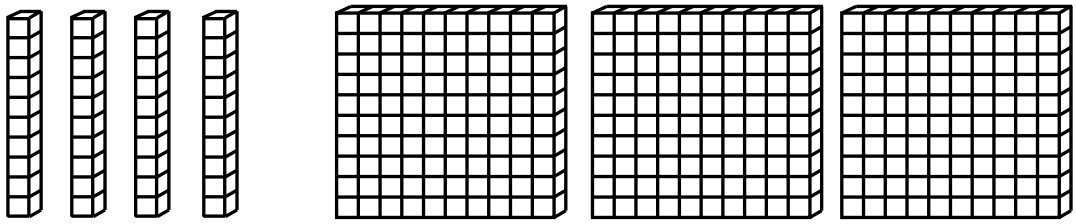

_____

6.

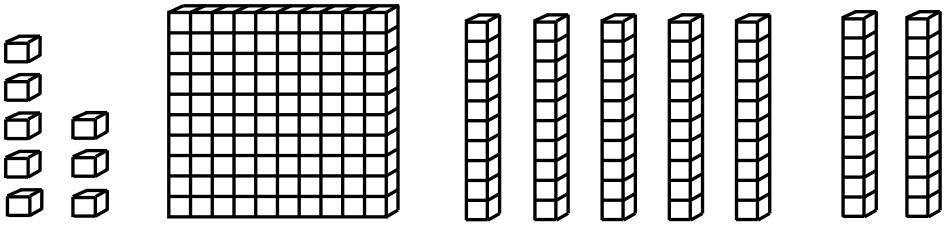

_____

© OAISD, November 2018

Quick Check - Form D

3rd Grade - Readiness Standard 1 - 2.NBT.3

Name_____ Date_____

Learning Target: I will identify numbers to 1,000.

Directions: Write each number shown by the base ten blocks. (Work time: 3 minutes)

1.

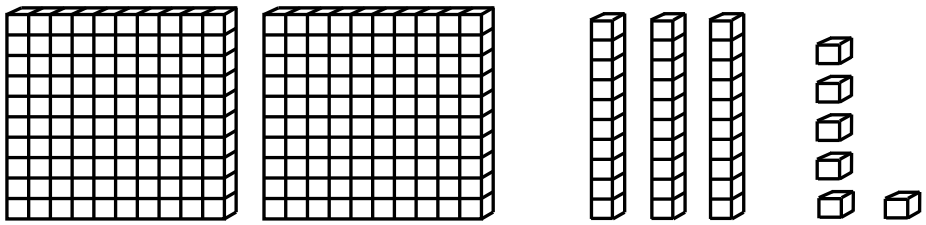

_____

2.

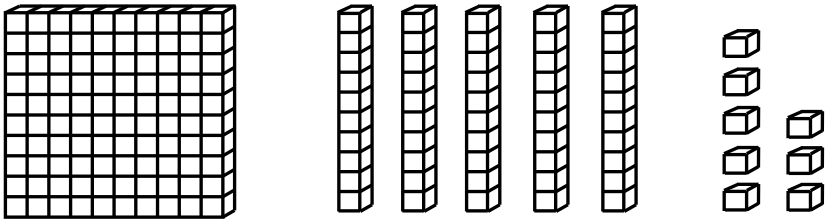

_____

3.

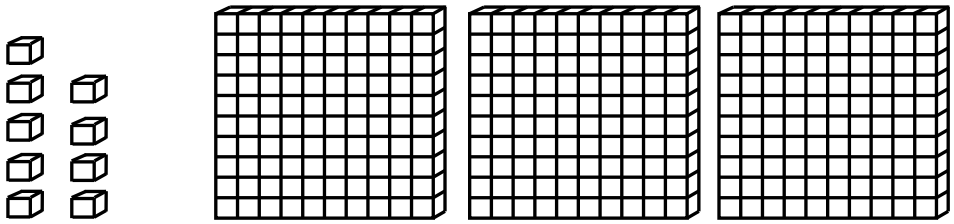

_____

© OAISD, November 2018

Quick Check - Form D

3rd Grade - Readiness Standard 1 - 2.NBT.3

4.

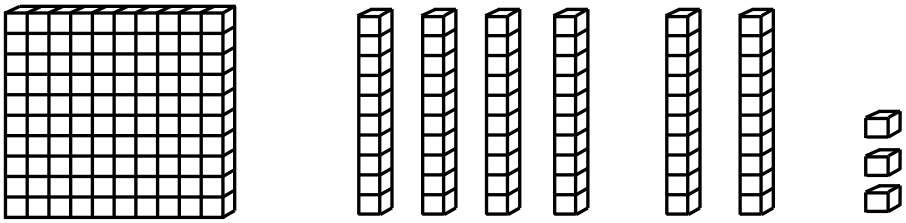

_____

5.

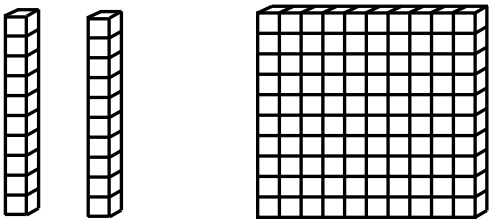

_____

6.

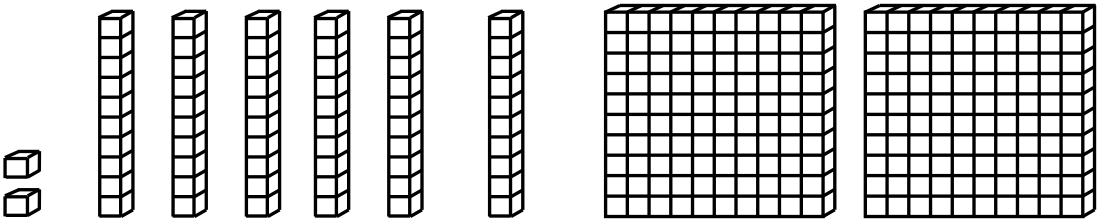

_____

© OAISD, November 2018

Name _____ Date _____

Learning Target: I will identify numbers to 1,000 3rd Grade - Readiness Standard 1 - 2.NBT.3

Session 5: Guided Practice (We Do)

We Do Together: (Teacher Actions)

- Use math drawings to build the mystery number.
- Then, write and say the expanded and standard form the mystery number

Supporting Math Talk:

- *The mystery number has ___ hundreds, ___ tens and ___ ones.*
- *The expanded form is ___ and the standard form of the number is ___.*

1.	What number can be shown using 2 hundreds, 7 ones and 3 tens? _____
2.	What number can be shown using 7 tens, 4 hundreds and 6 ones? _____
3.	What number can be shown using 8 ones, 3 tens and 6 hundreds? _____

© OAISD, November 2018

Name _____ Date _____

Learning Target: I will identify numbers to 1,000 3rd Grade - Readiness Standard 1 - 2.NBT.3

Session 5: Guided Practice (We Do - Continued)

You Do Together: (As a class, or in small groups)

- Students take turns leading to find the mystery number using math drawings and the expanded form.

4.	What number can be shown using 8 tens, 2 hundreds and 3 ones? _____
5.	What number can be shown using 7 ones, 5 tens and 2 hundreds? _____
6.	What number can be shown using 4 hundreds, 7 ones and 2 tens? _____

© OAISD, November 2018

Quick Check - Form E

3rd Grade - Readiness Standard 1 - 2.NBT.3

Name_____ Date_____

Learning Target: I will identify numbers to 1,000.

Directions: Write each number shown by the base ten blocks. (Work time: 3 minutes)

1.

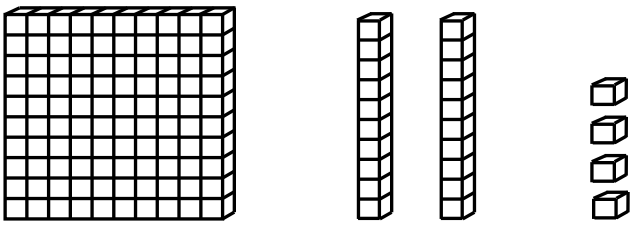

_____

2.

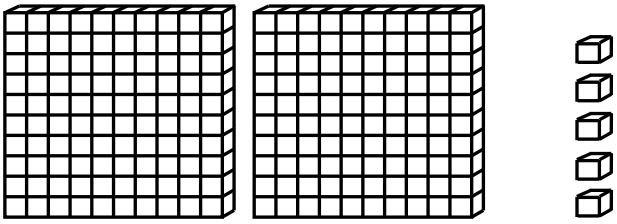

_____

3.

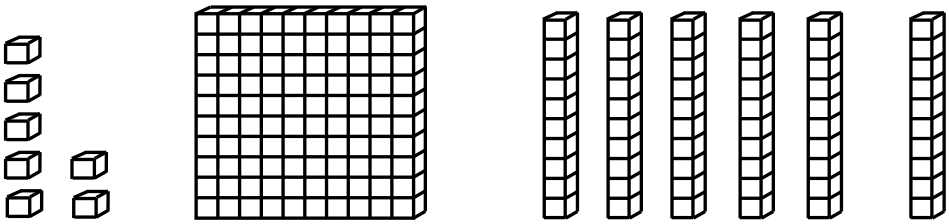

_____

© OAISD, November 2018

Quick Check - Form E

3rd Grade - Readiness Standard 1 - 2.NBT.3

4.

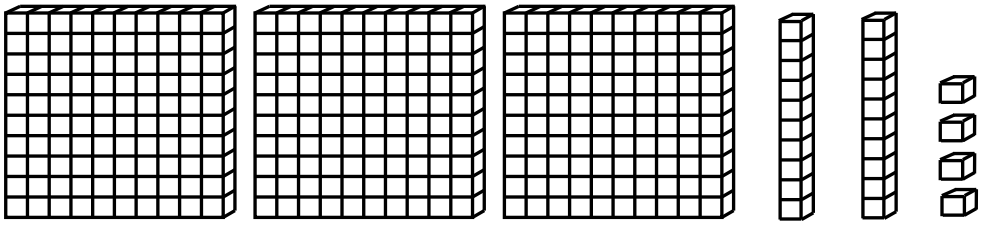

_____

5.

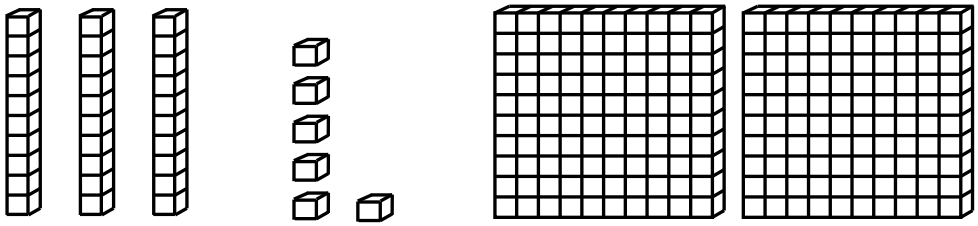

_____

6.

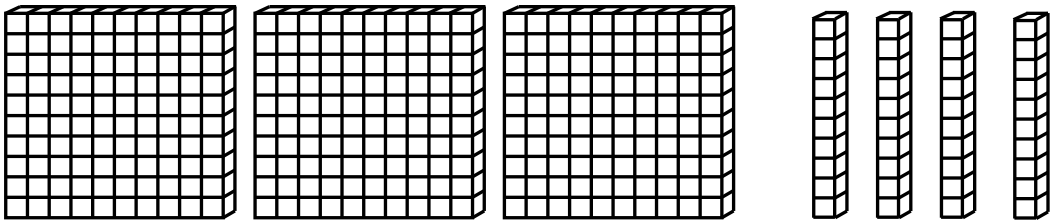

_____

© OAISD, November 2018

Name _____ Date _____

Learning Target: I will identify numbers to 1,000 3rd Grade - Readiness Standard 1 - 2.NBT.3

Session 6: Guided Practice (We Do)

We Do Together: (Teacher Actions)

- Use math drawings to build the mystery number.
- Then, write and say the expanded and standard form the mystery number

Supporting Math Talk:

- *The mystery number has ___ hundreds, ___ tens and ___ ones.*
- *The expanded form is ___ and the standard form of the number is ___.*

1.	What number can be shown using 4 hundreds, 5 ones and 6 tens? _____
2.	What number can be shown using 9 tens, 3 hundreds and 4 ones? _____
3.	What number can be shown using 9 ones, 5 tens and 4 hundreds? _____

© OAISD, November 2018

Name _____ Date _____

Learning Target: I will identify numbers to 1,000 3rd Grade - Readiness Standard 1 - 2.NBT.3

Session 6: Guided Practice (We Do - Continued)

You Do Together: (As a class, or in small groups)

- Students take turns leading to find the mystery number using math drawings and the expanded form.

4.	What number can be shown using 7 tens, 4 hundreds and 6 ones? _____
5.	What number can be shown using 7 ones, 4 tens and 2 hundreds? _____
6.	What number can be shown using 4 hundreds, 8 ones and 7 tens? _____

© OAISD, November 2018

Quick Check - Form F

3rd Grade - Readiness Standard 1 - 2.NBT.3

Name_____ Date_____

Learning Target: I will identify numbers to 1,000.

Directions: Write each number shown by the base ten blocks. (Work time: 3 minutes)

1.

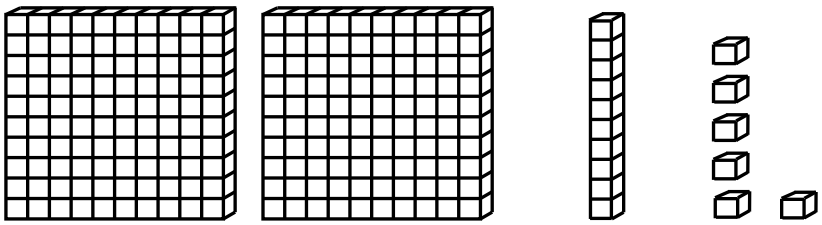

_____

2.

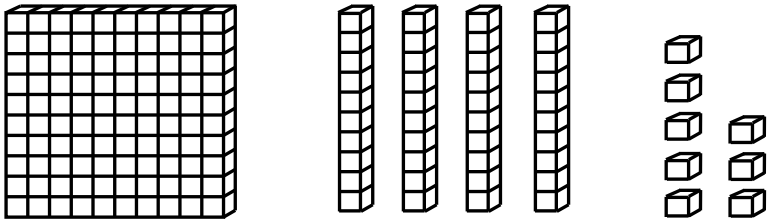

_____

3.

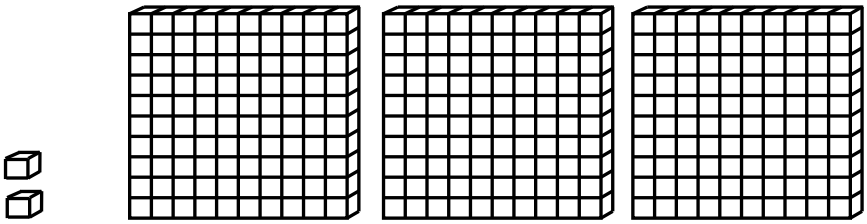

_____

© OAISD, November 2018

Quick Check - Form F

3rd Grade - Readiness Standard 1 - 2.NBT.3

4.

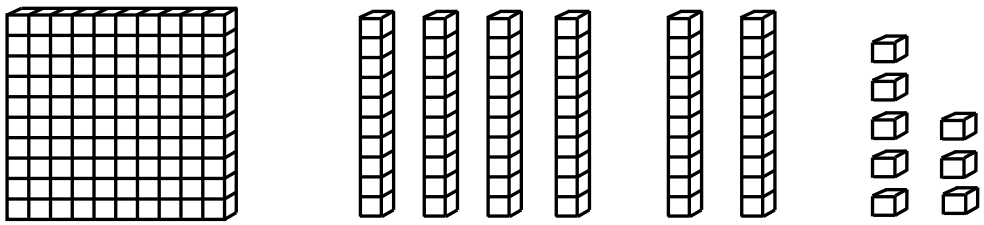

_____

5.

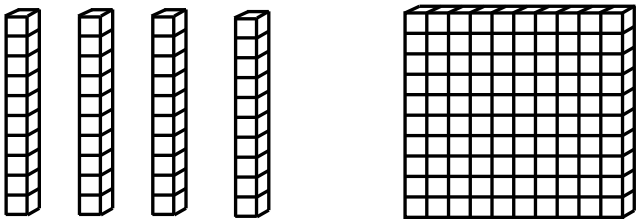

_____

6.

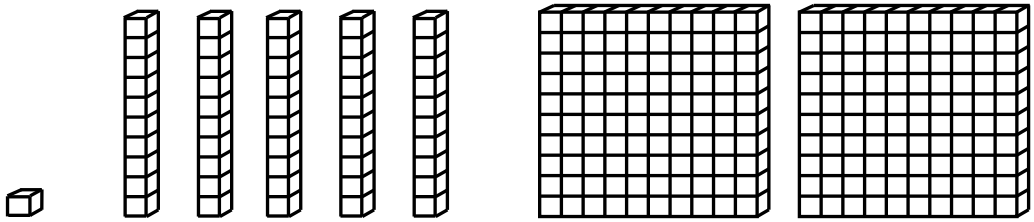

_____

© OAISD, November 2018

Name _____ Date _____

Learning Target: I will identify numbers to 1,000 3rd Grade - Readiness Standard 1 - 2.NBT.3

Session 7: Guided Practice (We Do)

We Do Together: (Teacher Actions)

- For each number shown below, write and say the standard form or the number if you know it.
- Use the expanded form of the number to check your answer or to find your answer.

Supporting Math Talk:

- *The number has ___ hundreds, ___ tens and ___ ones.*
- *The expanded form of the number is ___ and the standard form is ___.*

1.

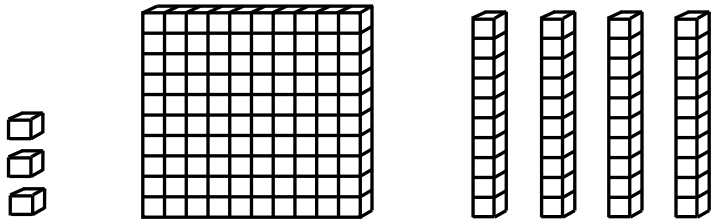

_____

2.

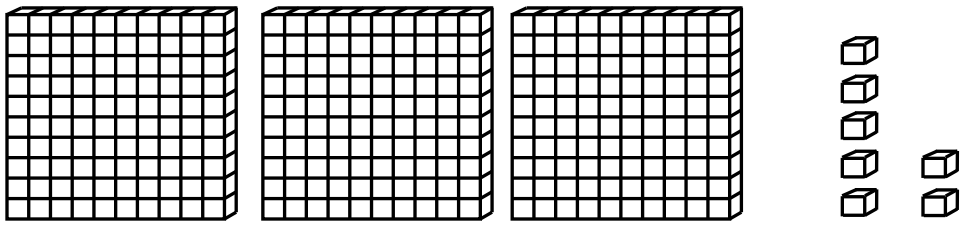

_____

3.

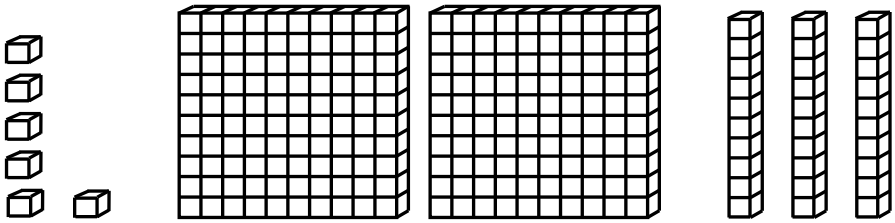

_____

© OAISD, November 2018

Name _____ Date _____

Learning Target: I will identify numbers to 1,000 3rd Grade - Readiness Standard 1 - 2.NBT.3

Session 7: Guided Practice (We Do - Continued)

You Do Together: (As a class, or in small groups)

- Students take turns leading to find the standard form of each number shown below.

Supporting Math Talk:

- *The number has ___ hundreds, ___ tens and ___ ones.*
- *The expanded form of the number is ___ and the standard form is ___.*

4.

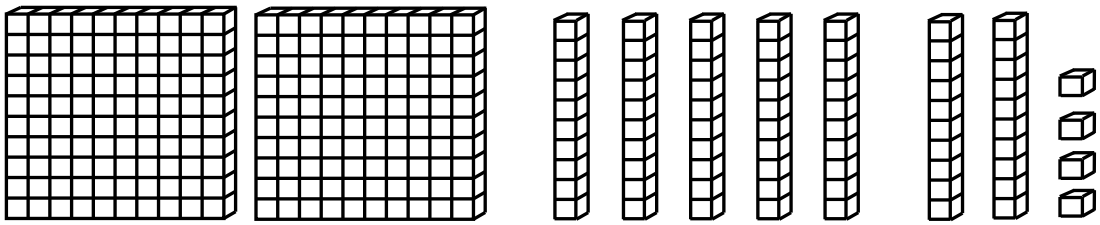

_____

5.

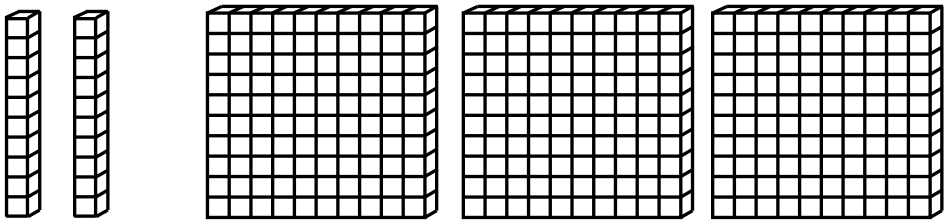

_____

6.

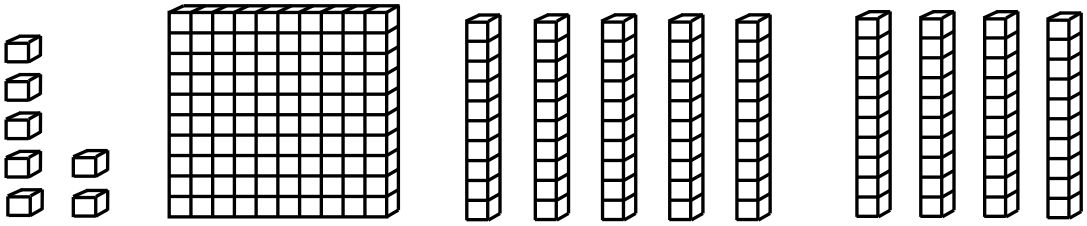

_____

© OAISD, November 2018

Quick Check - Form G

3rd Grade - Readiness Standard 1 - 2.NBT.3

Name_____ Date_____

Learning Target: I will identify numbers to 1,000.

Directions: Write each number shown by the base ten blocks. (Work time: 3 minutes)

1.

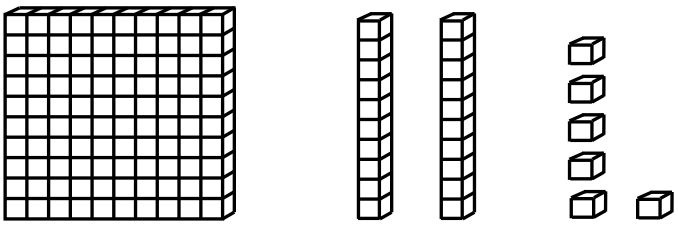

_____

2.

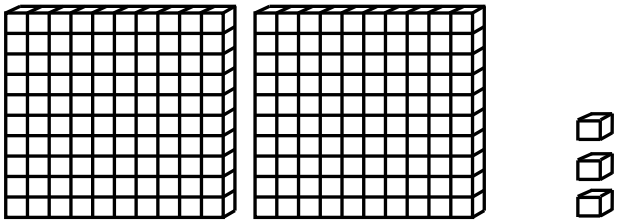

_____

3.

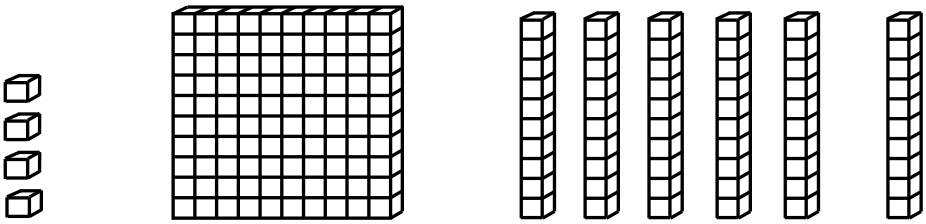

_____

© OAISD, November 2018

Quick Check - Form G

3rd Grade - Readiness Standard 1 - 2.NBT.3

4.

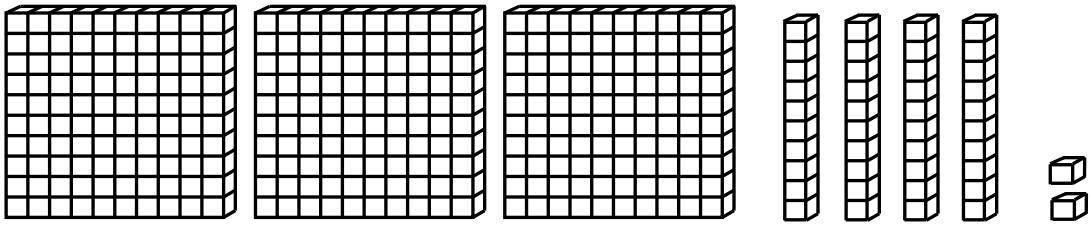

_____

5.

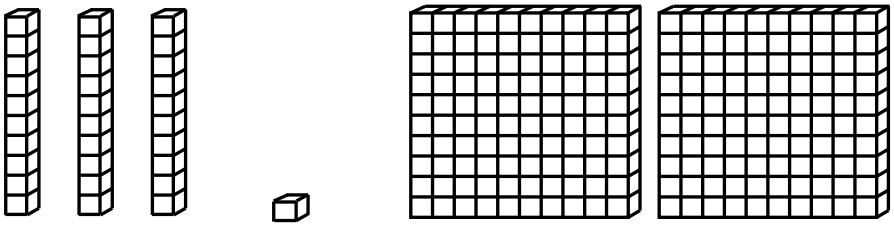

_____

6.

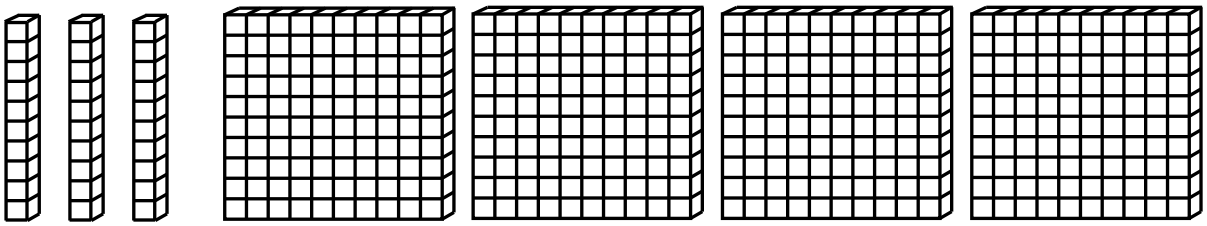

_____

© OAISD, November 2018

Name _____ Date _____

Learning Target: I will identify numbers to 1,000 3rd Grade - Readiness Standard 1 - 2.NBT.3

Session 8: Guided Practice (We Do)

We Do Together: (Teacher Actions)

- For each number shown below, write and say the standard form or the number if you know it.
- Use the expanded form of the number to check your answer or to find your answer.

Supporting Math Talk:

- *The number has ___ hundreds, ___ tens and ___ ones.*
- *The expanded form of the number is ___ and the standard form is ___.*

1.

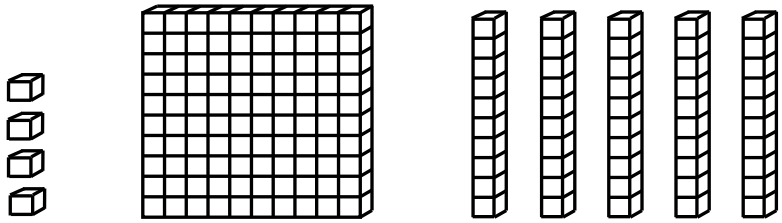

_____

2.

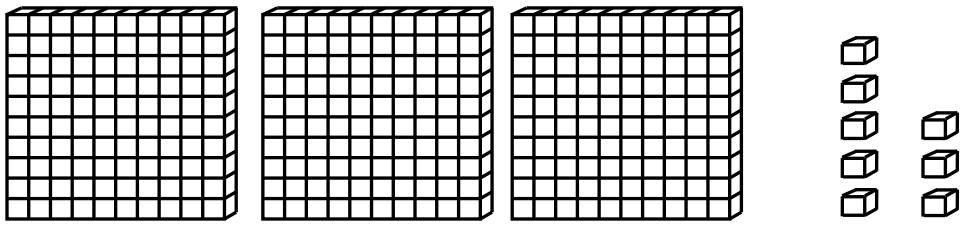

_____

3.

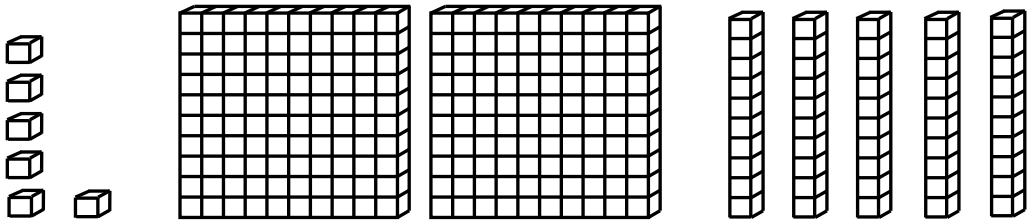

_____

© OAISD, November 2018

Name _____ Date _____

Learning Target: I will identify numbers to 1,000 3rd Grade - Readiness Standard 1 - 2.NBT.3

Session 8: Guided Practice (We Do - Continued)

You Do Together: (As a class, or in small groups)

- Students take turns leading to find the standard form of each number shown below.

Supporting Math Talk:

- *The number has ___ hundreds, ___ tens and ___ ones.*
- *The expanded form of the number is ___ and the standard form is ___.*

4.

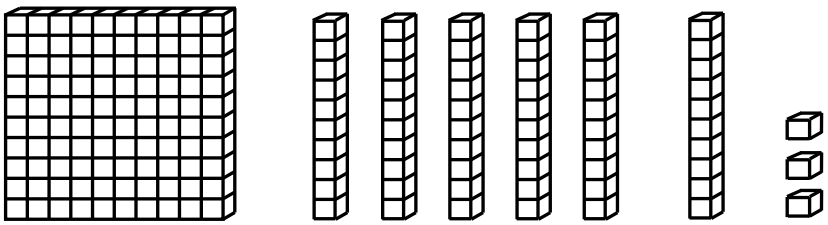

_____

5.

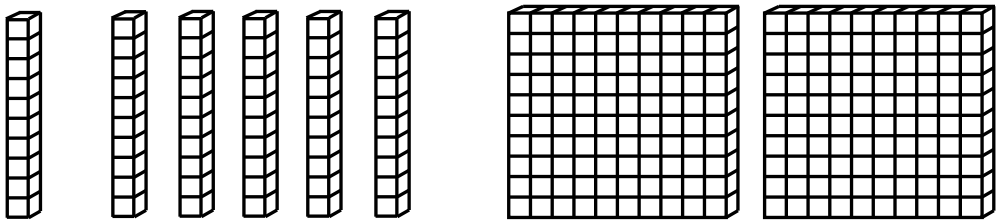

_____

6.

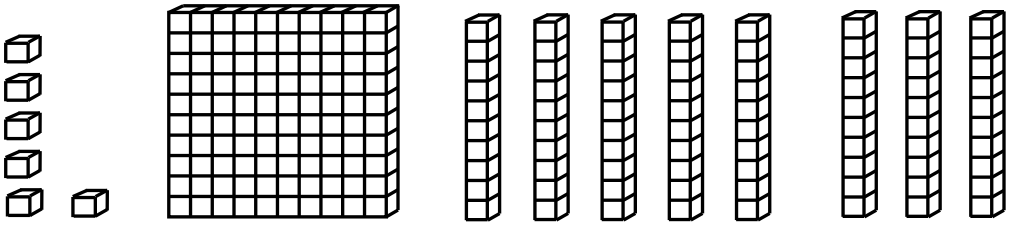

_____

Quick Check - Form H

3rd Grade - Readiness Standard 1 - 2.NBT.3

Name_____ Date_____

Learning Target: I will identify numbers to 1,000.

Directions: Write each number shown by the base ten blocks. (Work time: 3 minutes)

1.

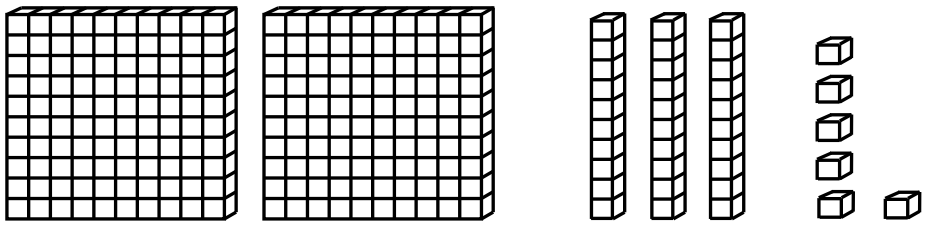

_____

2.

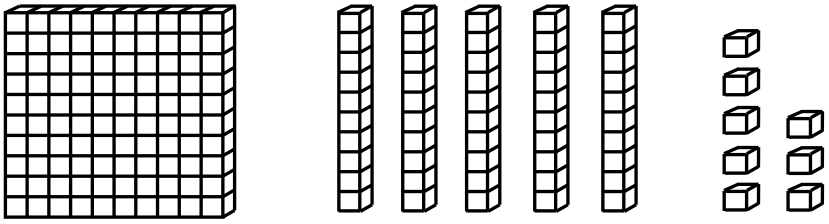

_____

3.

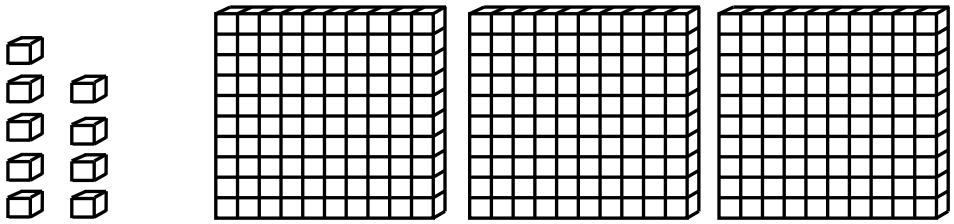

_____

© OAISD, November 2018

Quick Check - Form H

3rd Grade - Readiness Standard 1 - 2.NBT.3

4.

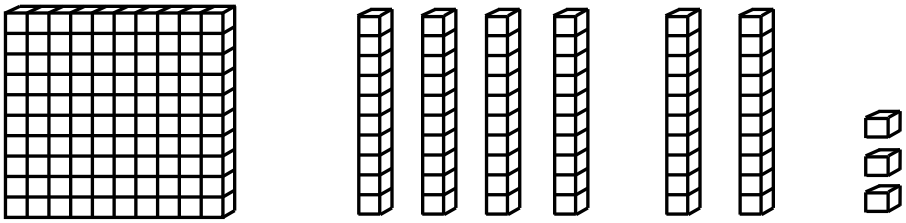

_____

5.

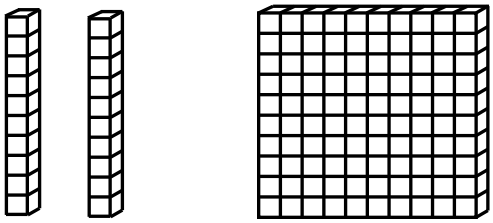

_____

6.

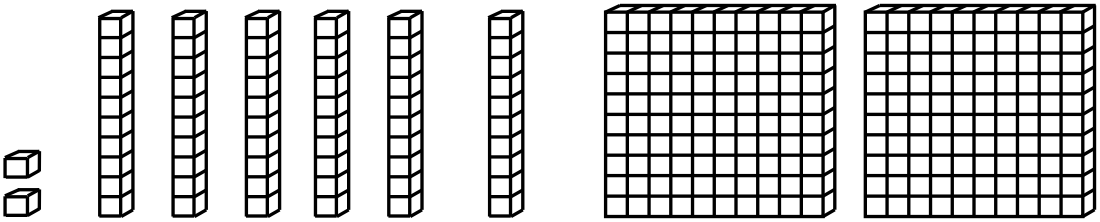

_____

© OAISD, November 2018