Growth Chart

1st Grade - Readiness Standard 1 - K.CC.5

Name_____ Date_____

Learning Target: I will count up to 20 objects.

Goal: 5 out of 6 correct

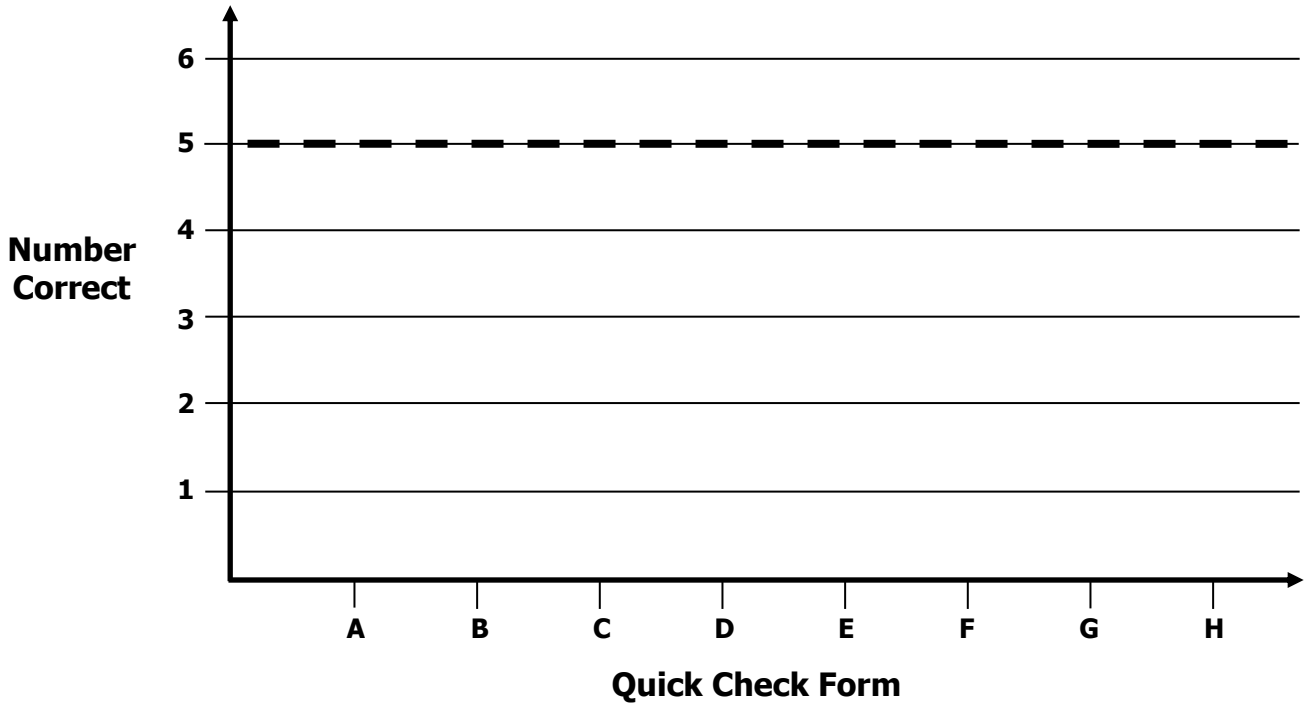

Intervention	Date	Score
Session 1:		
Session 2:		
Session 3:		
Session 4:		
Session 5:		
Session 6:		
Session 7:		
Session 8:		

© OAISD, November 2018

Quick Check - Form A

1st Grade - Readiness Standard 1 - K.CC.5

Name_____ Date_____

Learning Target: I will count up to 20 objects.

Directions: Write how many dots are in each group. (Work time: 3 minutes)

1.

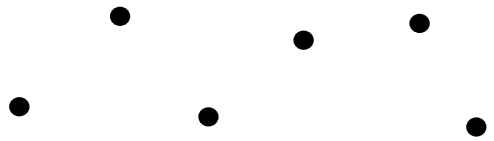

_____

2.

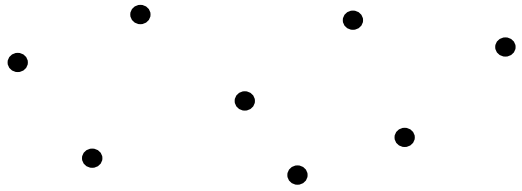

_____

3.

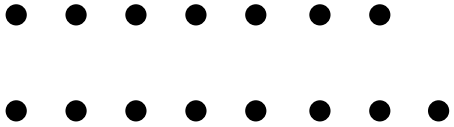

_____

4.

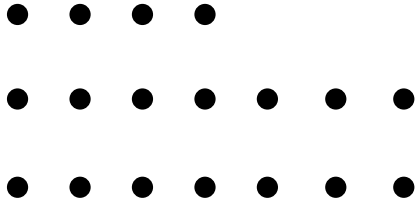

_____

5.

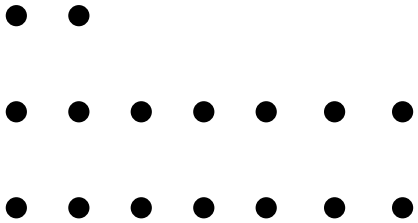

_____

6.

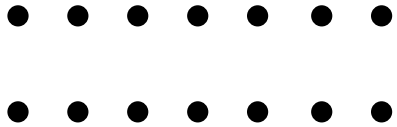

_____

© OAISD, November 2018

Quick Check - Form B

1st Grade - Readiness Standard 1 - K.CC.5

Name_____ Date_____

Learning Target: I will count up to 20 objects.

Directions: Write how many dots are in each group. (Work time: 3 minutes)

1.

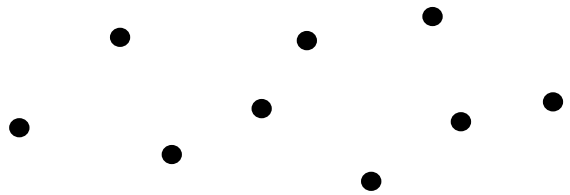

_____

2.

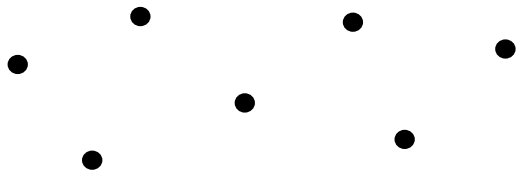

_____

3.

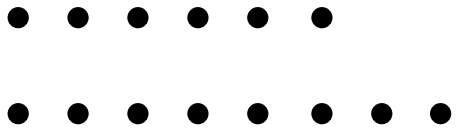

_____

4.

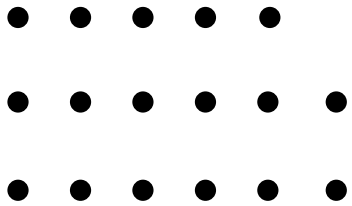

_____

5.

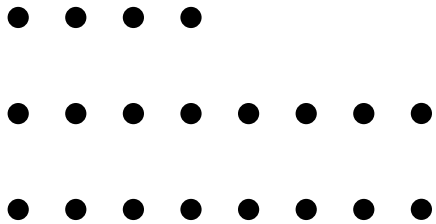

_____

6.

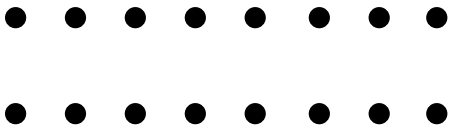

_____

© OAISD, November 2018

Quick Check - Form C

1st Grade - Readiness Standard 1 - K.CC.5

Name_____ Date_____

Learning Target: I will count up to 20 objects.

Directions: Write how many dots are in each group. (Work time: 3 minutes)

1.

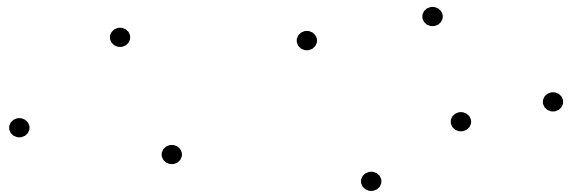

_____

2.

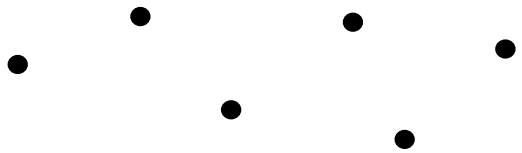

_____

3.

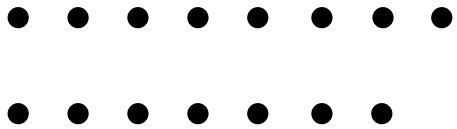

_____

4.

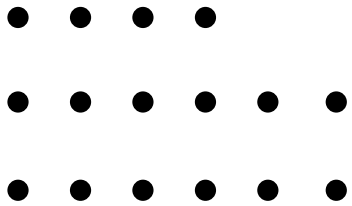

_____

5.

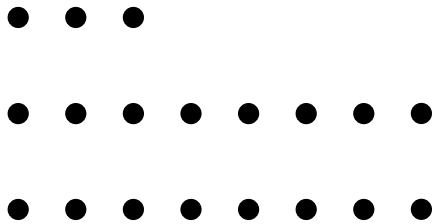

_____

6.

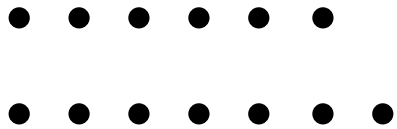

_____

© OAISD, November 2018

Quick Check - Form D

1st Grade - Readiness Standard 1 - K.CC.5

Name_____ Date_____

Learning Target: I will count up to 20 objects.

Directions: Write how many dots are in each group. (Work time: 3 minutes)

1.

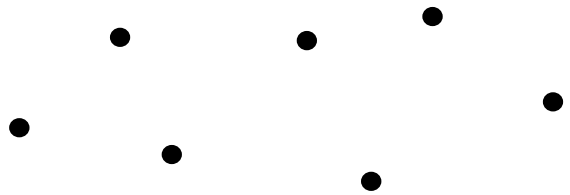

_____

2.

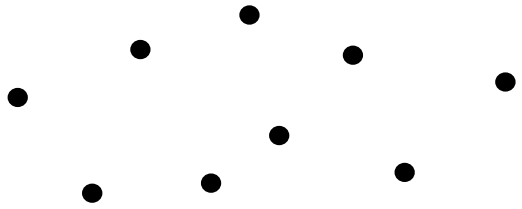

_____

3.

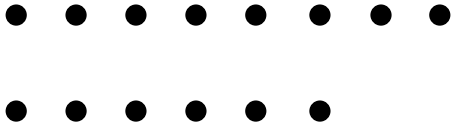

_____

4.

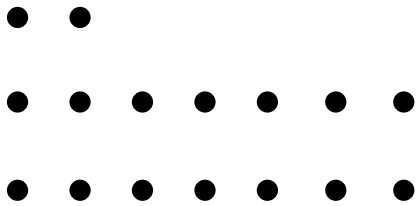

_____

5.

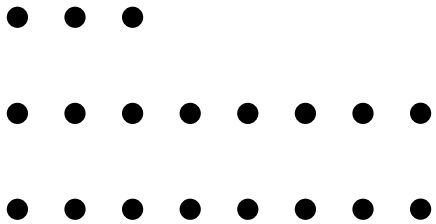

_____

6.

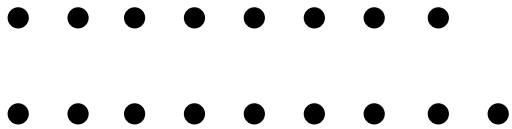

_____

© OAISD, November 2018

Quick Check - Form E

1st Grade - Readiness Standard 1 - K.CC.5

Name_____ Date_____

Learning Target: I will count up to 20 objects.

Directions: Write how many dots are in each group. (Work time: 3 minutes)

1.

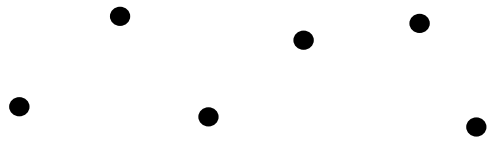

_____

2.

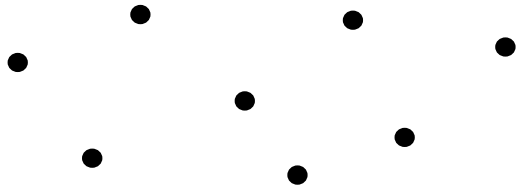

_____

3.

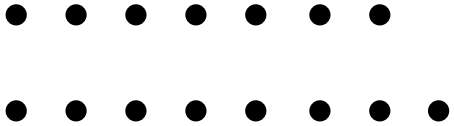

_____

4.

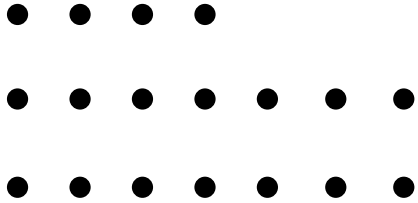

_____

5.

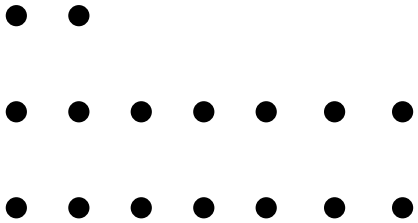

_____

6.

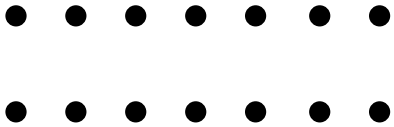

_____

© OAISD, November 2018

Quick Check - Form F

1st Grade - Readiness Standard 1 - K.CC.5

Name_____ Date_____

Learning Target: I will count up to 20 objects.

Directions: Write how many dots are in each group. (Work time: 3 minutes)

1.

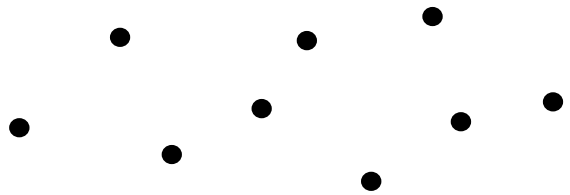

_____

2.

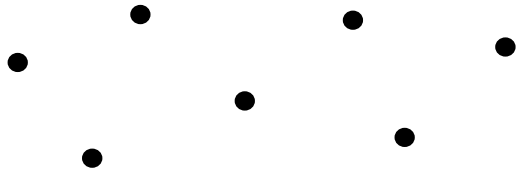

_____

3.

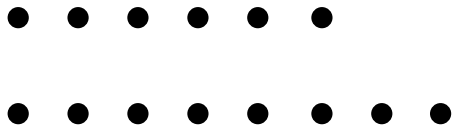

_____

4.

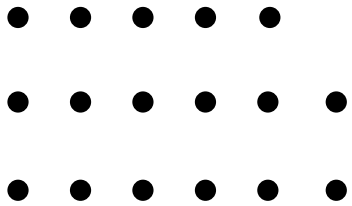

_____

5.

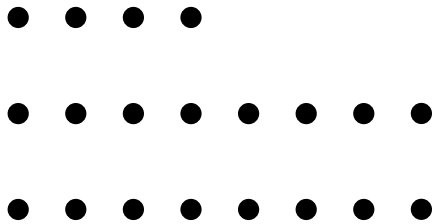

_____

6.

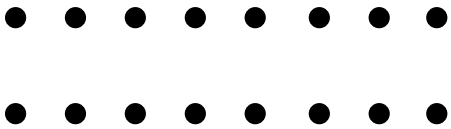

_____

© OAISD, November 2018

Quick Check - Form G

1st Grade - Readiness Standard 1 - K.CC.5

Name_____ Date_____

Learning Target: I will count up to 20 objects.

Directions: Write how many dots are in each group. (Work time: 3 minutes)

1.

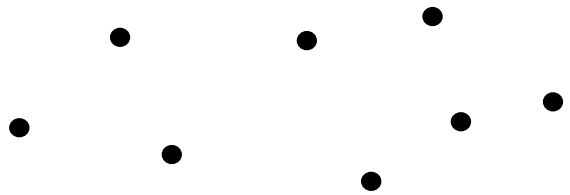

_____

2.

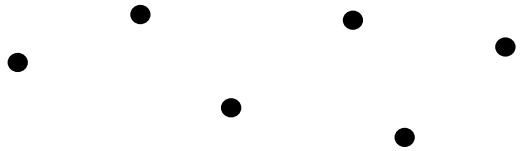

_____

3.

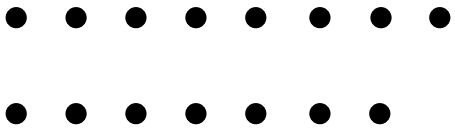

_____

4.

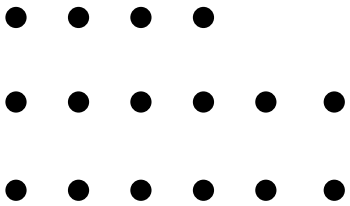

_____

5.

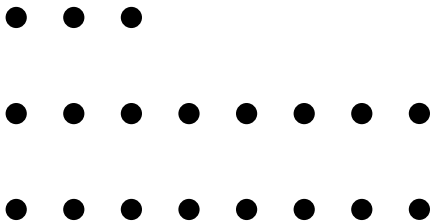

_____

6.

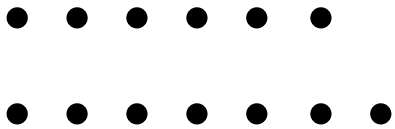

_____

© OAISD, November 2018

Quick Check - Form H

1st Grade - Readiness Standard 1 - K.CC.5

Name_____ Date_____

Learning Target: I will count up to 20 objects.

Directions: Write how many dots are in each group. (Work time: 3 minutes)

1.

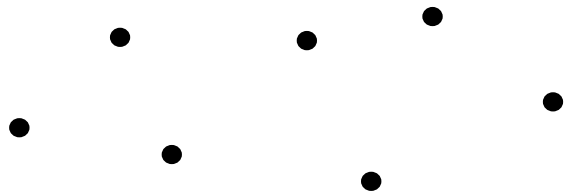

_____

2.

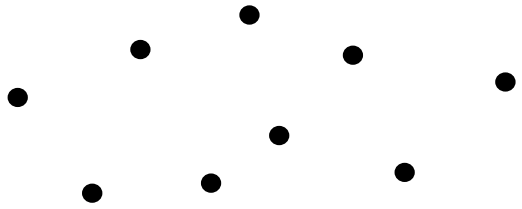

_____

3.

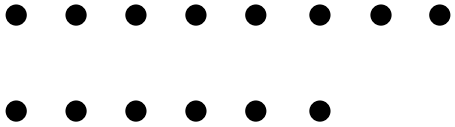

_____

4.

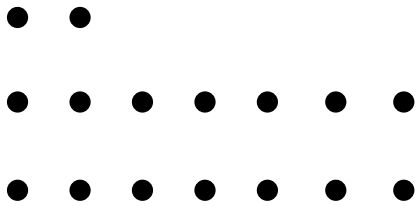

_____

5.

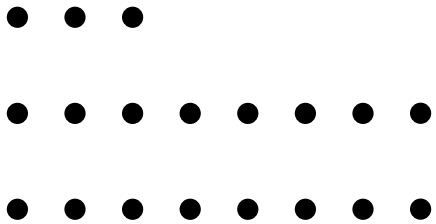

_____

6.

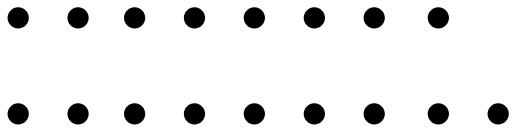

_____

© OAISD, November 2018