Visual Guided Practice

Name: _____

Learning Target: I will subtract numbers within 5.

Form A

1. We Do Together

Draw 5 circles and cross out 2

Take away to **subtract**	**Write** the missing number
5 – 2 = _____	5 = 2 + _____

2. Reflect: What questions do you have about subtracting numbers within 5?

3. You Do Together

Draw 3 circles and cross out 1

Take away to **subtract**	**Write** the missing number
3 – 1 = _____	3 = 1 + _____

Draw 4 circles and cross out 3

Take away to **subtract**	**Write** the missing number
4 – 3 = _____	4 = 3 + _____

© OAISD, April 2022

Visual Guided Practice

Name: _____

Learning Target: I will subtract numbers within 5.

Form B

1. We Do Together

Draw 4 circles and cross out 2

Take away to **subtract**	**Write** the missing number
4 – 2 = _____	4 = 2 + _____

2. Reflect: What questions do you have about subtracting numbers within 5?

3. You Do Together

Draw 3 circles and cross out 2

Take away to **subtract**	**Write** the missing number
3 – 2 = _____	3 = 2 + _____

Draw 5 circles and cross out 1

Take away to **subtract**	**Write** the missing number
5 – 1 = _____	5 = 1 + _____

© OAISD, April 2022

Visual Guided Practice

Name: _____

Learning Target: I will subtract numbers within 5.

Form C

1. We Do Together

Draw 5 circles and cross out 2

Take away to **subtract**	**Write** the missing number
5 – 2 = _____	5 = 2 + _____

2. Reflect: What questions do you have about subtracting numbers within 5?

3. You Do Together

Draw 3 circles and cross out 1

Take away to **subtract**	**Write** the missing number
3 – 1 = _____	3 = 1 + _____

Draw 4 circles and cross out 3

Take away to **subtract**	**Write** the missing number
4 – 3 = _____	4 = 3 + _____

© OAISD, April 2022