Visual Guided Practice

Name: _____

Learning Target: I will simplify numerical expressions with integer exponents.

Form A

Directions: Apply the meaning and properties of exponents to simplify each expression.

1. We Do Together

a.	b.	c.
$6^7 \bullet 6^{-2}$ $\frac{6 \bullet 6 \bullet 6 \bullet 6 \bullet 6 \bullet 6 \bullet 6}{\square}$ $6^{\square}$ **Multiplying Powers Property:** $6^7 \bullet 6^{-2} = 6^{\square} = 6^{\square}$	$\frac{5^3}{5^7}$ $\frac{5 \bullet 5 \bullet 5}{\square}$ $\frac{1}{\square}$ $\frac{1}{\square}$ or $5^{\square}$ **Dividing Powers Property:** $\frac{5^3}{5^7} = 5^{\square} = 5^{\square} = \frac{1}{\square}$	$(9^3)^2$ $9^{\square} \bullet 9^{\square}$ $\square \bullet \square$ $9^{\square}$ **Power of a Power Property:** $(9^3)^2 = 9^{\square} = 9^{\square}$

2. Reflect: What questions do you have about simplifying expressions with exponents?

3. You Do Together

a.	b.	c.
$4^{-8} \bullet 4^2$ **Multiplying Powers Property:** $4^{-8} \bullet 4^2 = 4^{\square} = 4^{\square}$ $= \frac{1}{\square}$	$\frac{8^3}{8^7}$ **Dividing Powers Property:** $\frac{8^3}{8^7} = 8^{\square} = 8^{\square} = \frac{1}{\square}$	$(3^2)^4$ **Power of a Power Property:** $(3^2)^4 = 3^{\square} = 3^{\square}$

© OAISD, April 2022

Visual Guided Practice

Name: _____

Learning Target: I will simplify numerical expressions with integer exponents. **Form B**

Directions: Apply the meaning and properties of exponents to simplify each expression.

1. We Do Together

a.	b.	c.
$2^{-9} \bullet 2^{3}$ $\frac{2 \bullet 2 \bullet 2 \bullet 2 \bullet 2 \bullet 2 \bullet 2 \bullet 2 \bullet 2}{\square}$ $\frac{1}{\square}$ $\frac{1}{\square}$ or $2^{\square}$ **Multiplying Powers Property:** $2^{-9} \bullet 2^{3} = 2^{\square} = 2^{\square}$ $= \frac{1}{\square}$	$\frac{7^{6}}{7^{2}}$ $\frac{7 \bullet 7 \bullet 7 \bullet 7 \bullet 7 \bullet 7}{\square}$ $\square$ $7^{\square}$ **Dividing Powers Property:** $\frac{7^{6}}{7^{2}} = 7^{\square} = 7^{\square}$	$(5^{4})^{2}$ $5^{\square} \bullet 5^{\square}$ $\square \bullet \square$ $5^{\square}$ **Power of a Power Property:** $(5^{4})^{2} = 5^{\square} = 5^{\square}$

2. Reflect: What questions do you have about simplifying expressions with exponents?

3. You Do Together

a.	b.	c.
$9^{7} \bullet 9^{-3}$ **Multiplying Powers Property:** $9^{7} \bullet 9^{-3} = 9^{\square} = 9^{\square}$	$\frac{3^{2}}{3^{7}}$ **Dividing Powers Property:** $\frac{3^{2}}{3^{7}} = 3^{\square} = 3^{\square} = \frac{1}{\square}$	$(8^{3})^{2}$ **Power of a Power Property:** $(8^{3})^{2} = 8^{\square} = 8^{\square}$

© OAISD, April 2022

Visual Guided Practice Name: _____

Learning Target: I will simplify numerical expressions with integer exponents. **Form C**

Directions: Apply the meaning and properties of exponents to simplify each expression.

1. We Do Together

a.	**b.**	**c.**
$4^8 \bullet 4^{-3}$ $\frac{4 \bullet 4 \bullet 4 \bullet 4 \bullet 4 \bullet 4 \bullet 4 \bullet 4}{\square}$ $4^{\square}$	$\frac{6^2}{6^7}$ $\frac{6 \bullet 6}{\square}$ $\frac{1}{\square}$ $\frac{1}{\square}$ or $6^{\square}$	$(7^3)^2$ $7^{\square} \bullet 7^{\square}$ $\square \bullet \square$ $7^{\square}$
Multiplying Powers Property: $4^8 \bullet 4^{-3} = 4^{\square} = 4^{\square}$	**Dividing Powers Property:** $\frac{6^2}{6^7} = 6^{\square} = 6^{\square} = \frac{1}{\square}$	**Power of a Power Property:** $(7^3)^2 = 7^{\square} = 7^{\square}$

2. Reflect: What questions do you have about simplifying expressions with exponents?

3. You Do Together

a.	**b.**	**c.**
$8^{-6} \bullet 8^2$	$\frac{3^7}{3^2}$	$(5^2)^4$
Multiplying Powers Property: $8^{-6} \bullet 8^2 = 8^{\square} = 8^{\square}$ $= \frac{1}{\square}$	**Dividing Powers Property:** $\frac{3^7}{3^2} = 3^{\square} = 3^{\square}$	**Power of a Power Property:** $(5^2)^4 = 5^{\square} = 5^{\square}$

© OAISD, April 2022