Name _____ Date _____

3rd Grade Readiness Screener - Spring

Questions 1-3: Find the number shown by the base ten blocks.

1.

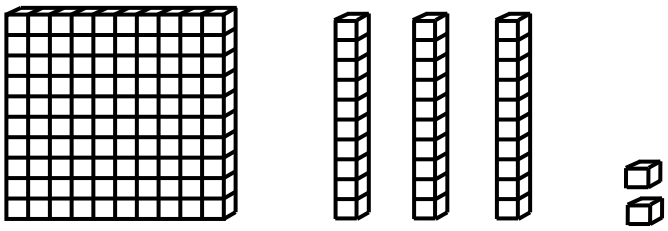

Answer: _____

2.

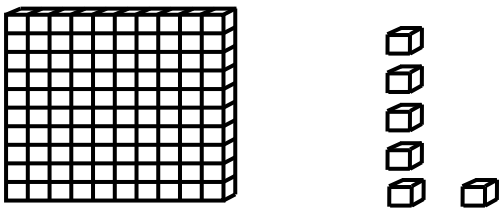

Answer: _____

3.

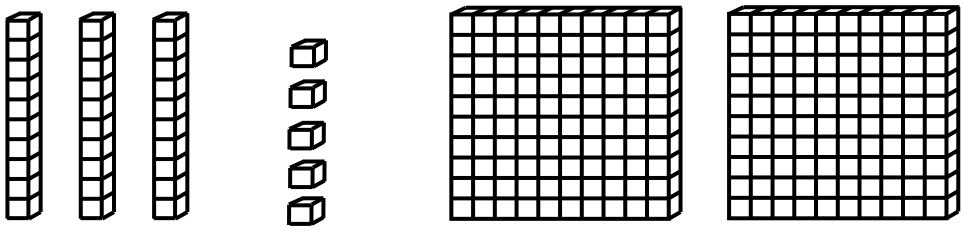

Answer: _____

STOP

Please stop, put your pencil down and wait for the next directions.

© OAISD, June 2020

Number Correct = _____

3rd Grade Readiness Screener - Spring

(continued)

Questions 4-6: Mentally add and subtract by 10 or 100.

4.

$$836 + 100$$

Answer: _____

5.

$$705 - 10$$

Answer: _____

6.

$$628 - 100$$

Answer: _____

STOP

Please stop, put your pencil down and wait for the next directions.

© OAISD, June 2020

Number Correct = _____

3rd Grade Readiness Screener - Spring

(continued)

Questions 7-9: Compare the numbers. **(<, >, =)**

7.

386 ___ 391

Answer: _____

8.

752 ___ 748

Answer: _____

9.

603 ___ 599

Answer: _____

STOP

Please stop, put your pencil down and wait for the next directions.

© OAISD, June 2020

Number Correct = _____

3rd Grade Readiness Screener - Spring

(continued)

Questions 10-12: Add the numbers.

10.

$$\begin{array}{r} 65 \\ +14 \\ \hline \end{array}$$

Answer: _____

11.

$57 + 29 =$ _____

Answer: _____

12.

$$\begin{array}{r} 74 \\ +62 \\ \hline \end{array}$$

Answer: _____

STOP

Please stop, put your pencil down and wait for the next directions.

© OAISD, June 2020

Number Correct = _____

3rd Grade Readiness Screener - Spring

(continued)

Questions 13-15: Subtract the numbers.

13.

$$\begin{array}{r} 78 \\ \underline{-25} \end{array}$$

Answer: _____

14.

$52 - 34 =$ _____

Answer: _____

15.

$$\begin{array}{r} 70 \\ \underline{-18} \end{array}$$

Answer: _____

STOP

Please stop, put your pencil down and wait for the next directions.

© OAISD, June 2020

Number Correct = _____

3rd Grade Readiness Screener - Spring

(continued)

Question 16. When you are told to begin, answer as many as you can in 1 minute.

$7 + 5 =$ ____	$5 + 9 =$ ____
$9 + 8 =$ ____	$4 + 8 =$ ____
$6 + 7 =$ ____	$8 + 8 =$ ____
$8 + 6 =$ ____	$9 + 3 =$ ____
$7 + 9 =$ ____	$8 + 7 =$ ____
$9 + 9 =$ ____	$8 + 5 =$ ____
$9 + 6 =$ ____	$7 + 7 =$ ____

STOP

Please stop, put your pencil down and wait for the next directions.

© OAISD, June 2020

Number Correct = _____

3rd Grade Readiness Screener - Spring

(continued)

Question 17. When you are told to begin, answer as many as you can in 1 minute.

13 – 5 = ____	16 – 9 = ____
11 – 2 = ____	12 – 6 = ____
11 – 7 = ____	15 – 8 = ____
14 – 5 = ____	13 – 9 = ____
12 – 9 = ____	16 – 8 = ____
12 – 3 = ____	11 – 8 = ____
14 – 7 = ____	15 – 6 = ____

STOP

Please stop, put your pencil down and wait for the next directions.

© OAISD, June 2020

Number Correct = _____