Name _____ Date _____

3rd Grade Readiness - Fall

Questions 1-3: Find the number shown by the base ten blocks.

1.

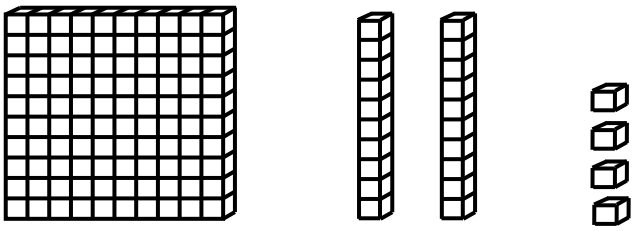

Answer: _____

2.

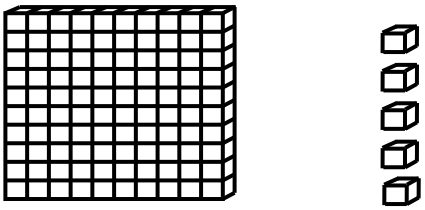

Answer: _____

3.

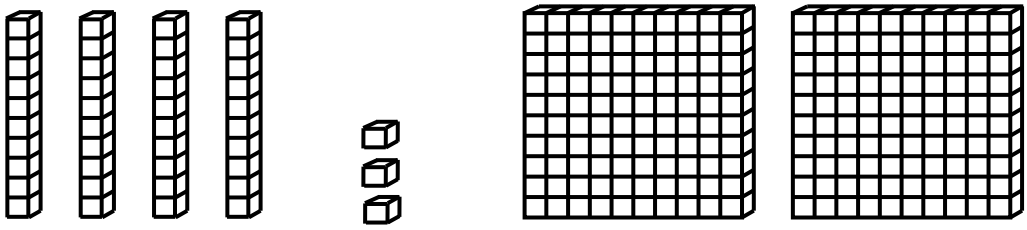

Answer: _____

STOP

Please stop, put your pencil down and wait for the next directions.

© OAISD, August 2022

Number Correct = _____

3rd Grade Readiness - Fall

(continued)

Questions 4-6: Mentally add and subtract by 10 or 100.

4.

$$825 + 100$$

Answer: _____

5.

$$603 - 10$$

Answer: _____

6.

$$719 - 100$$

Answer: _____

STOP

Please stop, put your pencil down and wait for the next directions.

© OAISD, August 2022

Number Correct = _____

3rd Grade Readiness - Fall

(continued)

Questions 7-9: Compare the numbers. **(<, >, =)**

7.

476 ___ 483

Answer: _____

8.

683 ___ 679

Answer: _____

9.

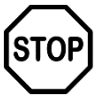

502 ___ 298

Answer: _____

Please stop, put your pencil down and wait for the next directions.

© OAISD, August 2022

Number Correct = _____

3rd Grade Readiness - Fall

(continued)

Questions 10-12: Add the numbers.

10.

$$\begin{array}{r} 67 \\ +\,22 \\ \hline \end{array}$$

Answer: _____

11.

$39 + 27 =$ _____

Answer: _____

12.

$$\begin{array}{r} 73 \\ +\,45 \\ \hline \end{array}$$

Answer: _____

STOP

Please stop, put your pencil down and wait for the next directions.

© OAISD, August 2022

Number Correct = _____

3rd Grade Readiness - Fall

(continued)

Questions 13-15: Subtract the numbers.

13.

$$\begin{array}{r} 75 \\ \underline{-32} \end{array}$$

Answer: _____

14.

$64 - 18 =$ _____

Answer: _____

15.

$$\begin{array}{r} 90 \\ \underline{-36} \end{array}$$

Answer: _____

STOP

Please stop, put your pencil down and wait for the next directions.

© OAISD, August 2022

Number Correct = _____

3rd Grade Readiness - Fall

(continued)

Question 16.

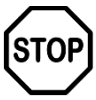

When you are told to begin, answer as many as you can in 1 minute.

$9 + 3 =$ ____	$8 + 6 =$ ____
$8 + 8 =$ ____	$6 + 7 =$ ____
$8 + 7 =$ ____	$7 + 9 =$ ____
$7 + 5 =$ ____	$5 + 9 =$ ____
$9 + 8 =$ ____	$4 + 8 =$ ____
$9 + 6 =$ ____	$7 + 7 =$ ____
$9 + 9 =$ ____	$8 + 5 =$ ____

Please stop, put your pencil down and wait for the next directions.

© OAISD, August 2022

Number Correct = _____

3rd Grade Readiness - Fall

(continued)

Question 17. When you are told to begin, answer as many as you can in 1 minute.

$12 - 3 =$ ____	$11 - 8 =$ ____
$13 - 9 =$ ____	$14 - 5 =$ ____
$16 - 8 =$ ____	$12 - 9 =$ ____
$11 - 7 =$ ____	$15 - 8 =$ ____
$12 - 6 =$ ____	$11 - 2 =$ ____
$16 - 9 =$ ____	$13 - 5 =$ ____
$15 - 6 =$ ____	$14 - 7 =$ ____

STOP

Please stop, put your pencil down and wait for the next directions.

© OAISD, August 2022

Number Correct = _____